World Cup Soccer Center: Geography

You will need:
- a pencil
- colored pencils
- a reference resource

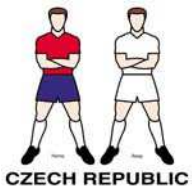

- *Matching Countries* map

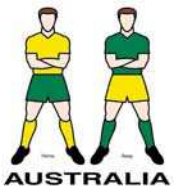

- *Matching Regions* worksheet

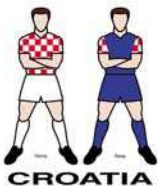

- *Learn the Regions* chart

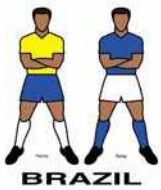

- *World Cup Pie Chart*

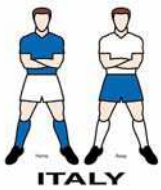

- *Countries and Regions* review questions

Activities

- Learn the Countries Match the numbers on the *Matching Countries* map to the flags and countries on the following page by writing the correct number in the blank next to the flag.
- Matching Regions (easy) Use the *Matching Regions* worksheet. Draw a line from each country to the correct region.
- Learn the Regions Thirty-two teams have qualified for the 2006 World Cup. Use a reference resource to find the region that each country is playing for, and complete the *Learn the Regions* chart.
- Learn the Regions Color each in each country in the *World Cup Pie Chart* with colored pencils. The color key at the bottom assigns a different color for each region.
- Use Your Knowledge Answer the *Countries and Regions* questions using the information from the map and/ or your research resource.

©2006abcteach.com

World Cup Soccer Center: Geography

Name _____

Matching Countries

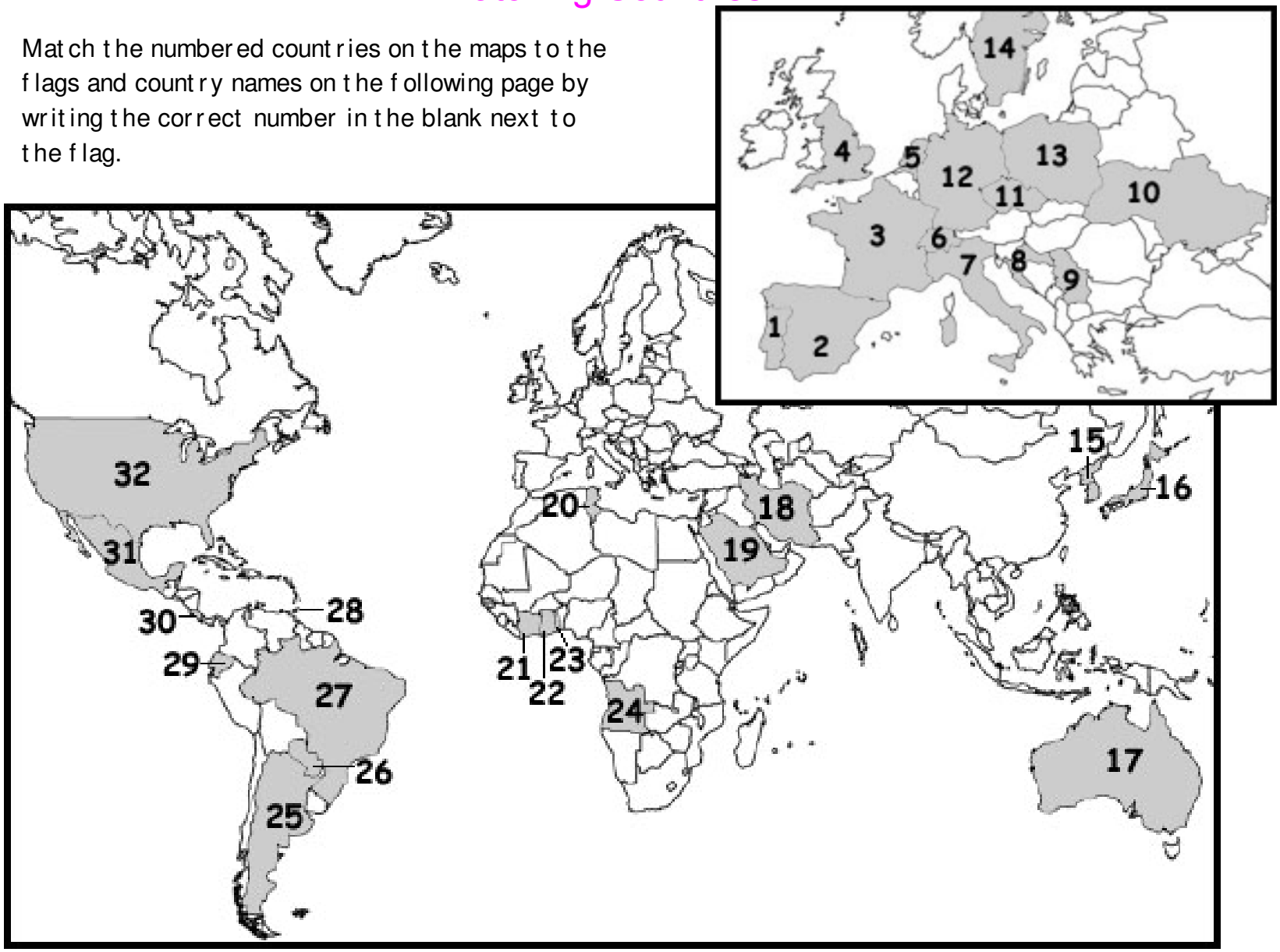

Match the numbered countries on the maps to the flags and country names on the following page by writing the correct number in the blank next to the flag.

Copyright 2006 abcteach.com

World Cup Soccer Center: Geography

Matching Countries

Name _____

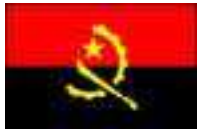
Angola

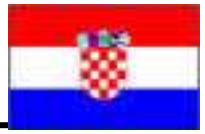
Croatia

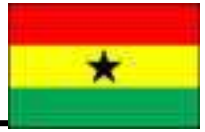
Ghana

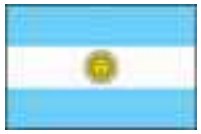
Argentina

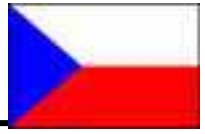
Czech Republic

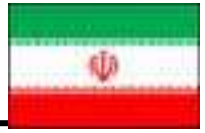
Iran

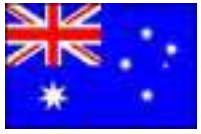
Australia

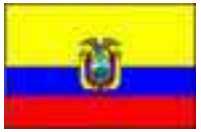
Ecuador

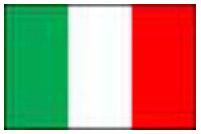
Italy

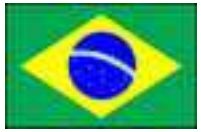
Brazil

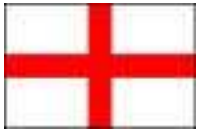
England

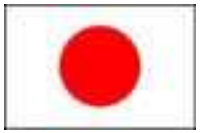
Japan

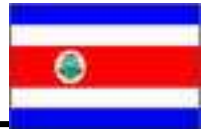
Costa Rica

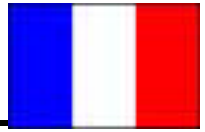
France

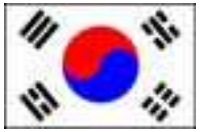
South Korea

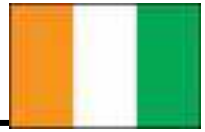
Cote d'Ivoire

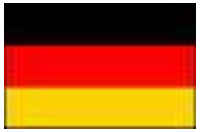
Germany

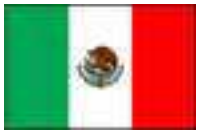
Mexico

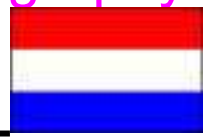
Netherlands

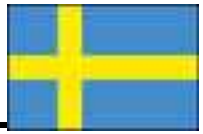
Sweden

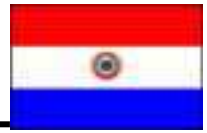
Paraguay

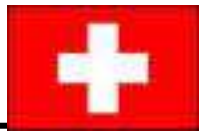
Switzerland

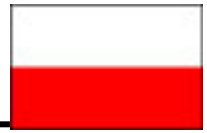
Poland

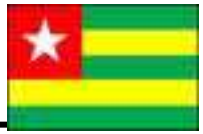
Togo

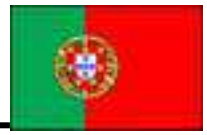
Portugal

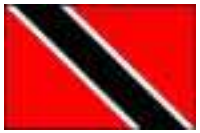
Trinidad and Tobago

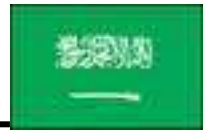
Saudi Arabia

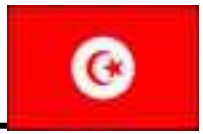
Tunisia

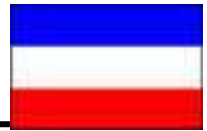
Serbia and Montenegro

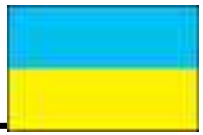
Ukraine

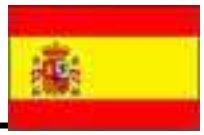
Spain

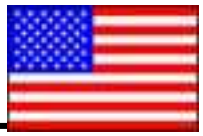
USA

Copyright 2006 abcteach.com

World Cup Soccer Center: Geography
Matching Countries

ANSWERS

24 Angola

25 Argentina

17 Australia

27 Brazil

30 Costa Rica

21 Cote d'Ivoire

8 Croatia

11 Czech Republic

29 Ecuador

4 England

3 France

12 Germany

22 Ghana

18 Iran

7 Italy

16 Japan

15 South Korea

31 Mexico

5 Netherlands

26 Paraguay

13 Poland

1 Portugal

19 Saudi Arabia

9 Serbia and Montenegro

2 Spain

14 Sweden

6 Switzerland

23 Togo

28 Trinidad and Tobago

20 Tunisia

10 Ukraine

32 USA

Copyright 2006 abcteach.com

World Cup Soccer Center: Geography

Matching Regions

Name: _____ Date: _____

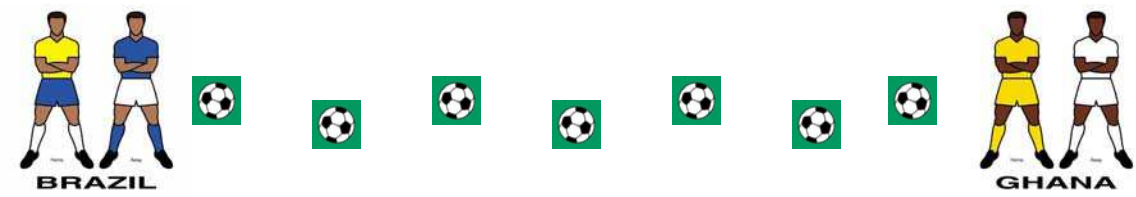

Match the country to its continent.

Country	Continent
USA	South America
Japan	Europe
Ghana	Asia
Italy	Africa
Brazil	North America

©2006abcteach.com

World Cup Soccer Center: Geography

Countries and Continents
Matching Answers

Country	Continent
USA	South America
Japan	Europe
Ghana	Asia
Italy	Africa
Brazil	North America

©2006abcteach.com

World Cup Soccer Center: Geography

Learn the Regions

REGION	COUNTRY	REGION	COUNTRY
	Angola		Argentina
	Australia		Brazil
	Costa Rica		Croatia
	Czech Republic		Ecuador
	England		France
	Germany		Ghana
	Iran		Italy
	Cote d'Ivoire		Japan
	Mexico		Netherlands
	Paraguay		Poland
	Portugal		Saudi Arabia
	Serbia & Montenegro		South Korea
	Spain		Sweden
	Switzerland		Togo
	Trinidad & Tobago		Tunisia
	Ukraine		USA

©2006abcteach.com

World Cup Participating Countries

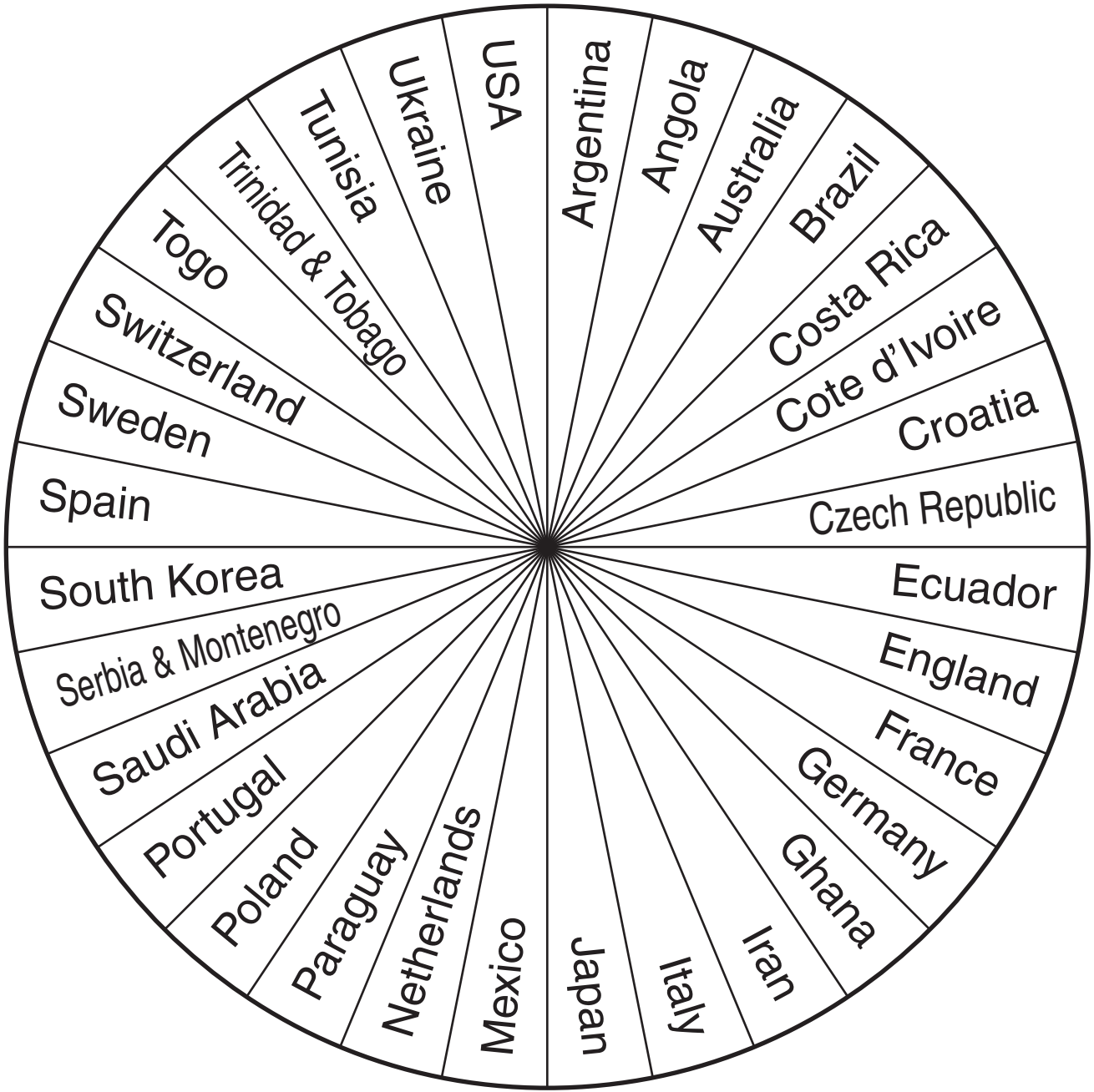

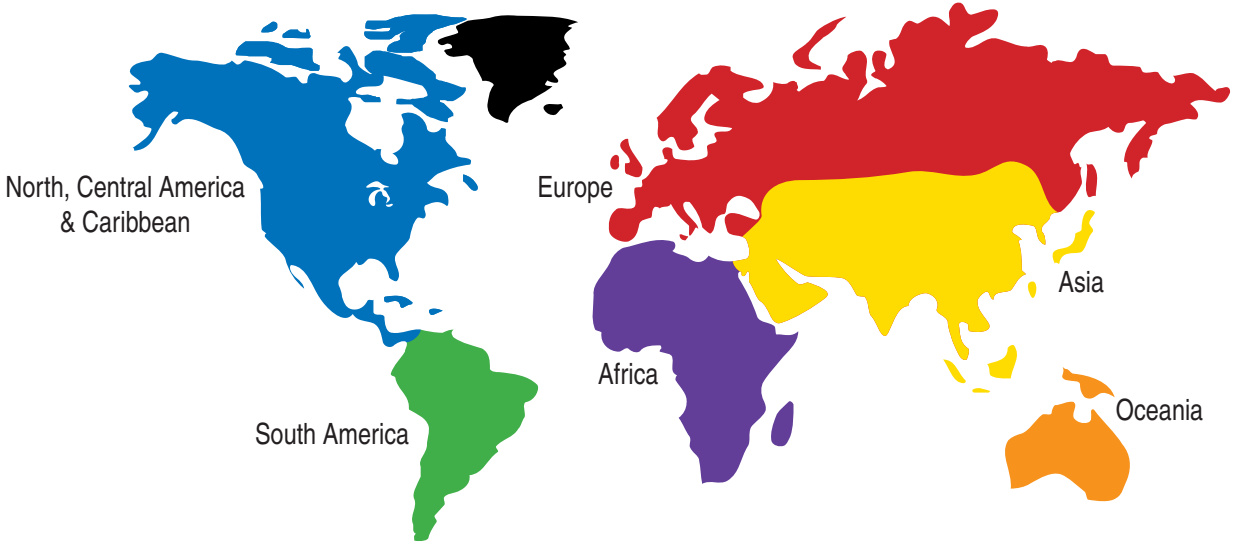

World Cup Participating Countries

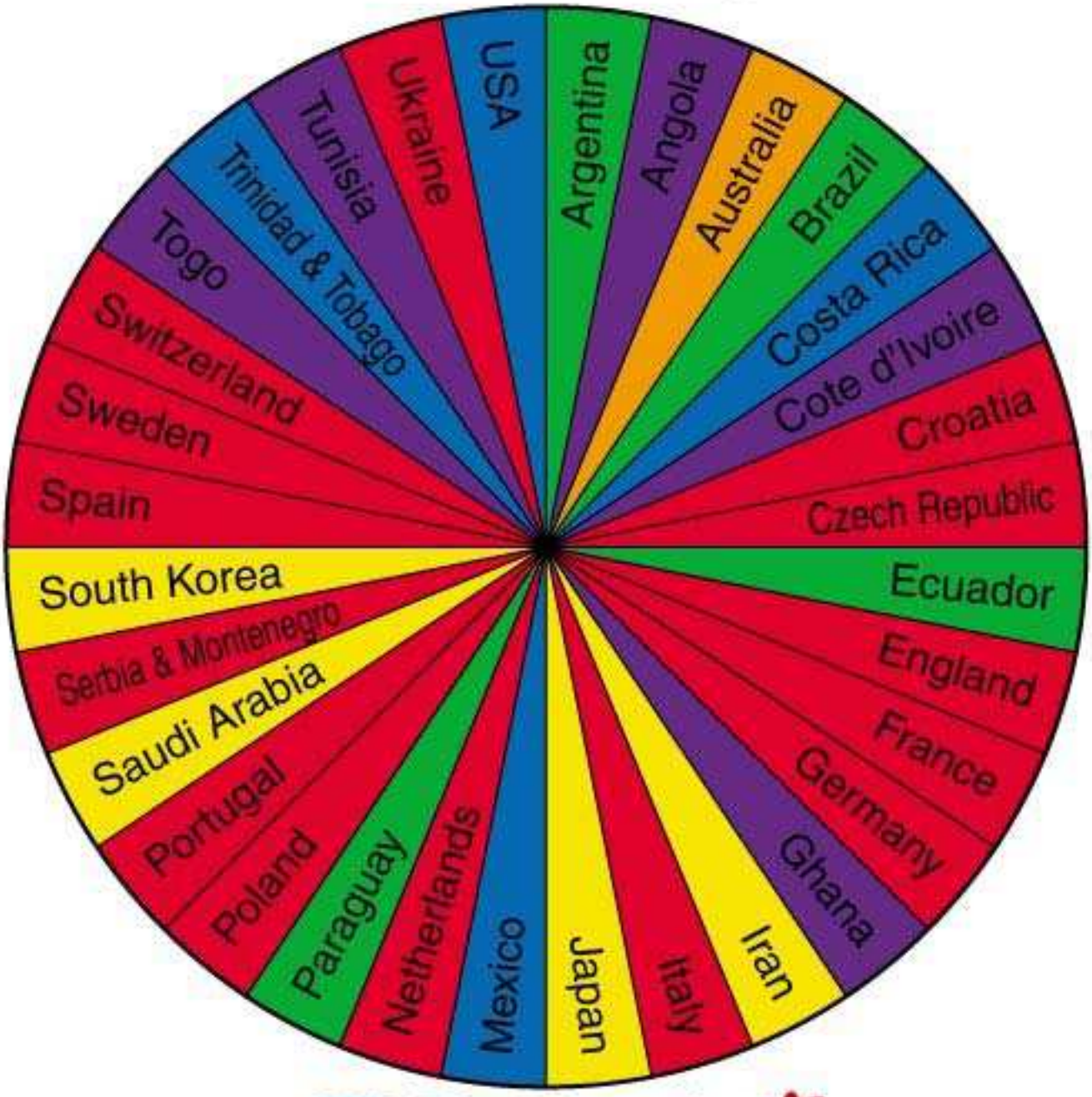

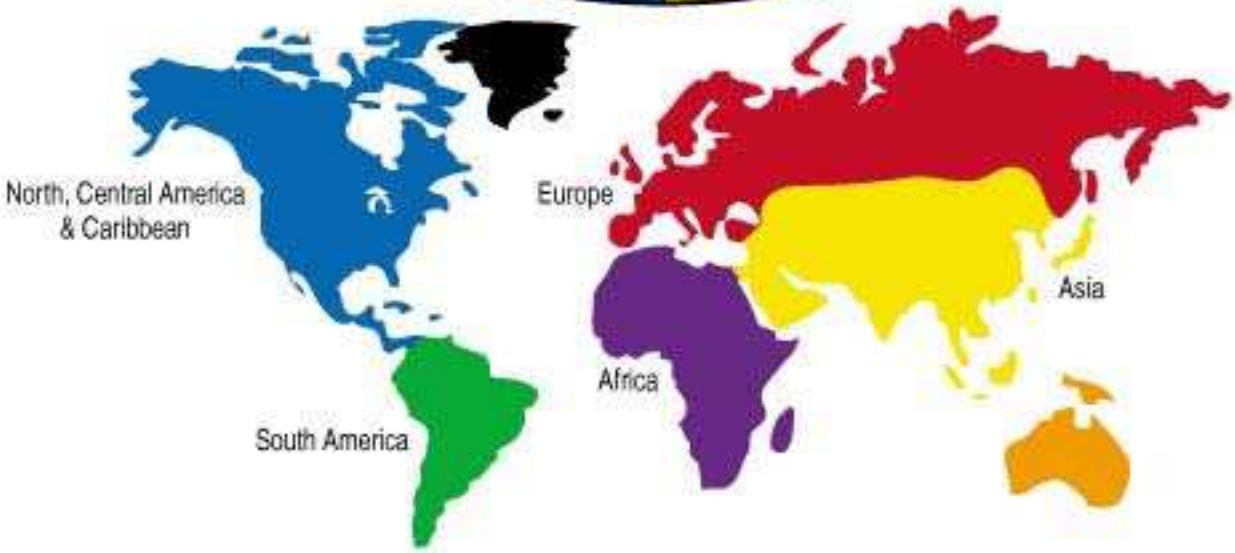

World Cup Participating Countries

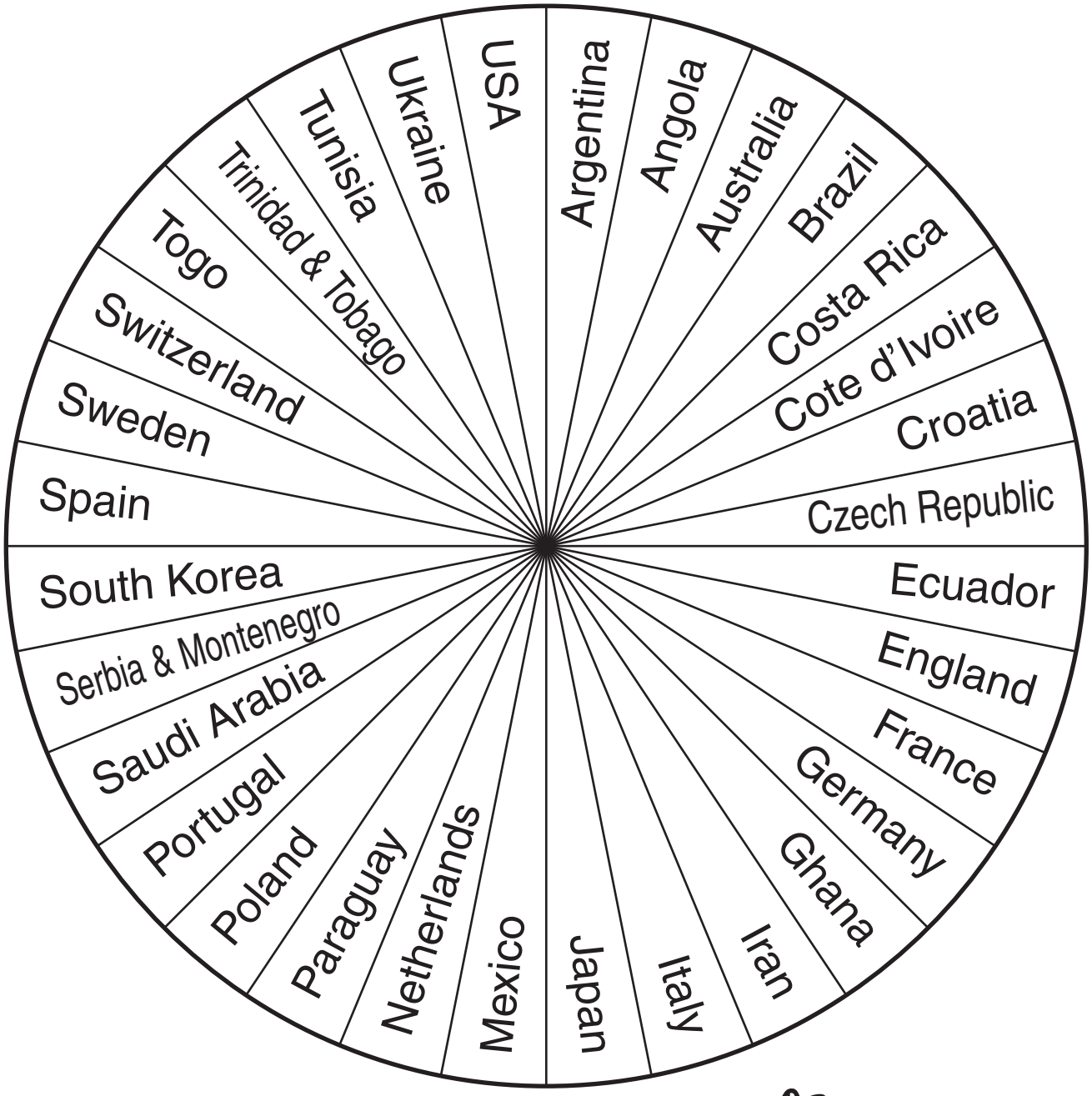

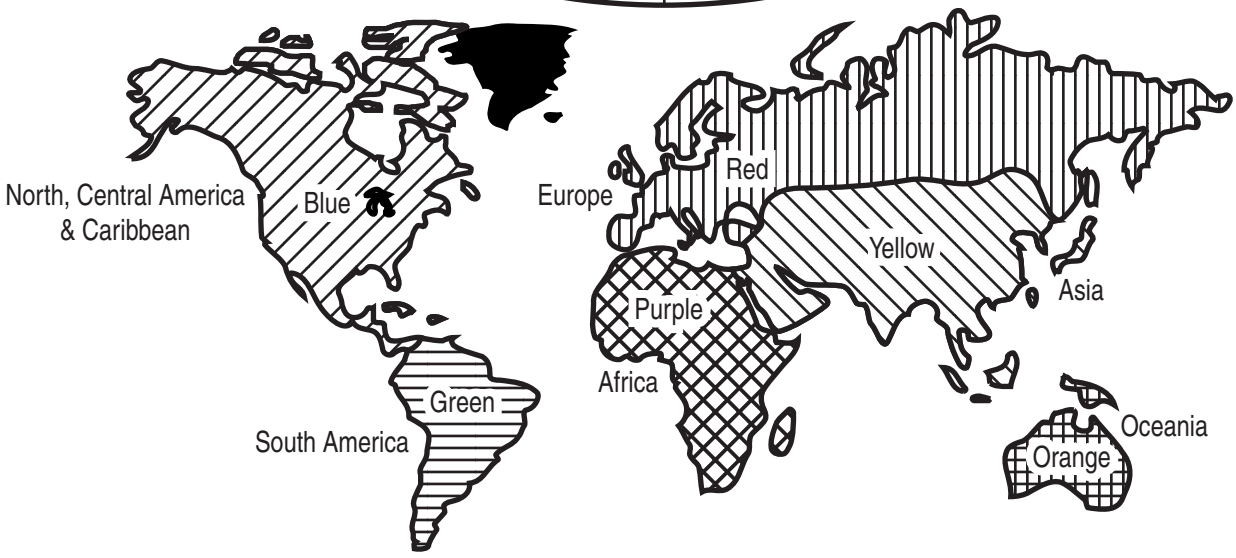

World Cup Participating Countries

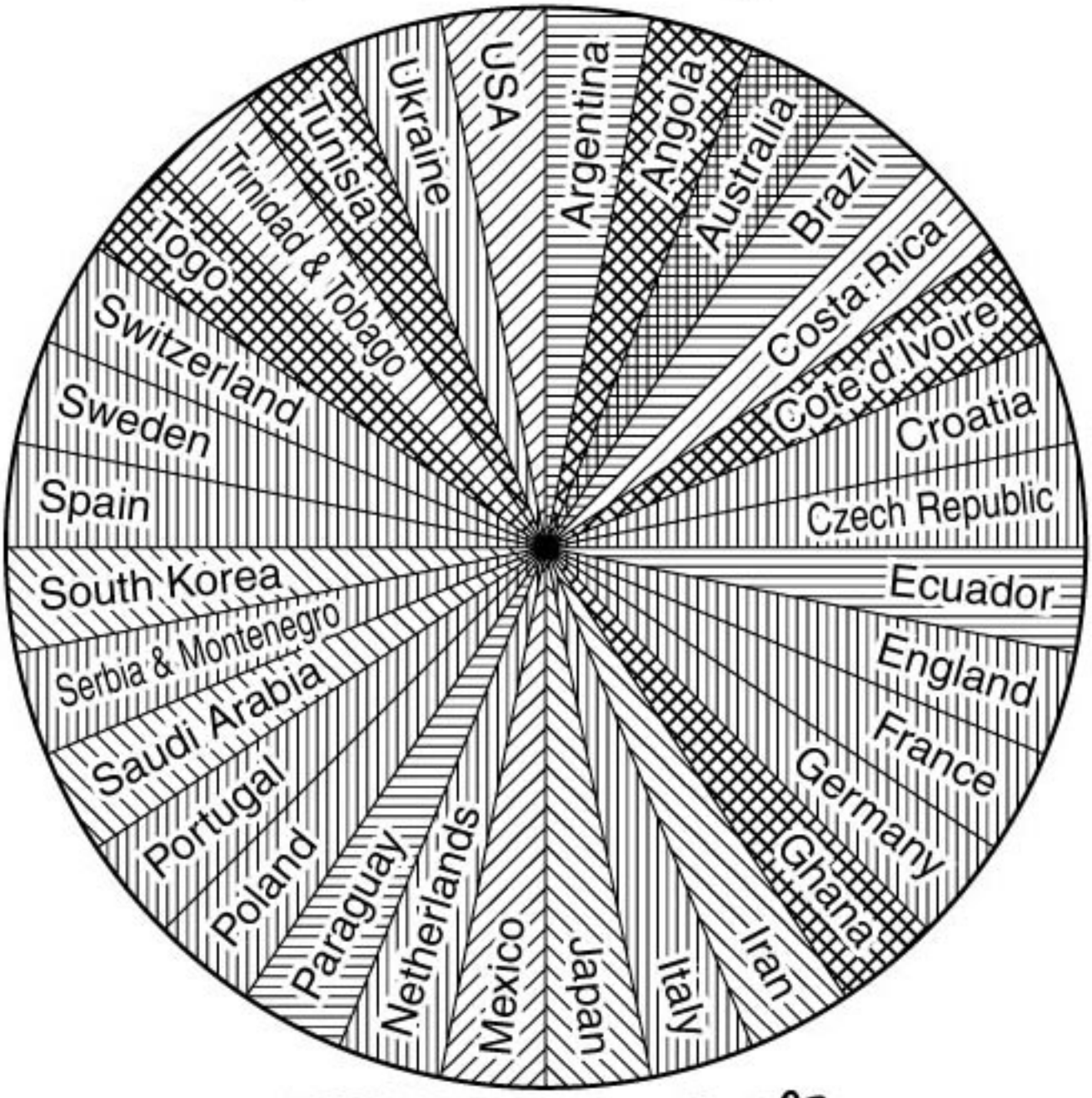

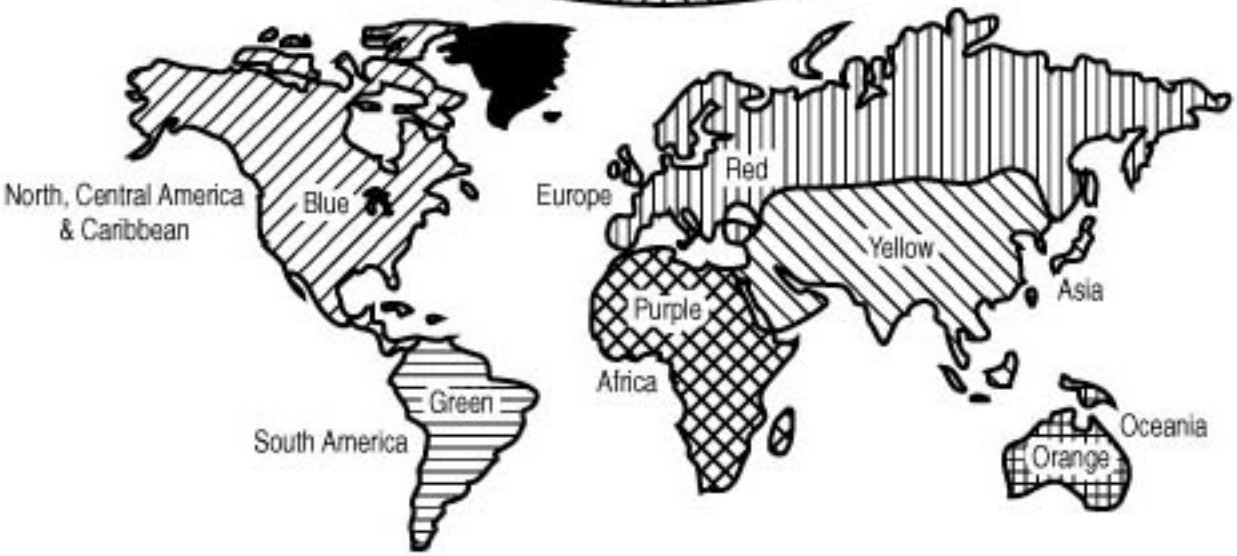

World Cup Soccer Center: Geography

Countries and Regions

Name: _____ Date: _____

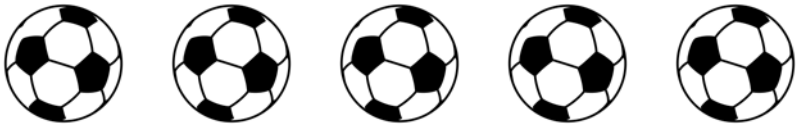

1. Which region had the most teams qualify for the World Cup?

2. Which region had only one team qualify for the World Cup?

3. Which continent didn't have a team qualify for the World Cup?

4. Germany is the host nation for the 2006 World Cup. On which continent is it located?

5. Which region had five teams qualify for the World Cup?

6. Which three regions had four teams each qualify for the World Cup?

©2006abcteach.com

World Cup Soccer Center: Geography

Countries and Regions

Answer Page:

1. Europe
2. Australia
3. Antarctica
4. Europe
5. Africa
6. South America, North America, Asia

©2006abcteach.com