Ma

KEY STAGE 3

TIER 6–8

2008

Mathematics test

Paper 1

Calculator **not** allowed

First name _____

Last name _____

School _____

Remember

- The test is 1 hour long.
- You **must not** use a calculator for any question in this test.
- You will need: pen, pencil, rubber, ruler and a pair of compasses.
- Some formulae you might need are on page 2.
- This test starts with easier questions.
- Try to answer all the questions.
- Write all your answers and working on the test paper – do not use any rough paper. Marks may be awarded for working.
- Check your work carefully.
- Ask your teacher if you are not sure what to do.

For marker's use only

TOTAL MARKS	

Sourced from SATs-Papers.co.uk
http://www.SATs-Papers.co.uk

Instructions

Answers

This means write down your answer or show your working and write down your answer.

Calculators

You **must not** use a calculator to answer any question in this test.

Formulae

You might need to use these formulae

Trapezium

Area = $\frac{1}{2}(a + b)h$

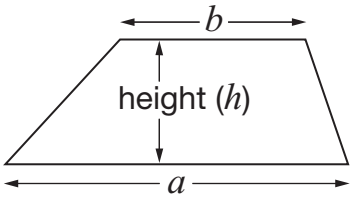

Prism

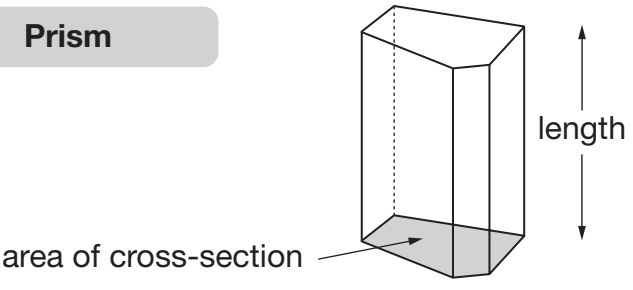

Volume = area of cross-section × length

Sourced from SATs-Papers.co.uk http://www.SATs-Papers.co.uk

1. Match each expression on the left with the equivalent expression on the right.

The first one is done for you.

$3d + d$	3
	$2d$
$3d - d$	$3d$
	$4d$
$3d \times d$	$2d^2$
	$3d^2$
$3d \div d$	$2d^3$

2 marks

Sourced from SATs-Papers.co.uk http://www.SATs-Papers.co.uk

2.

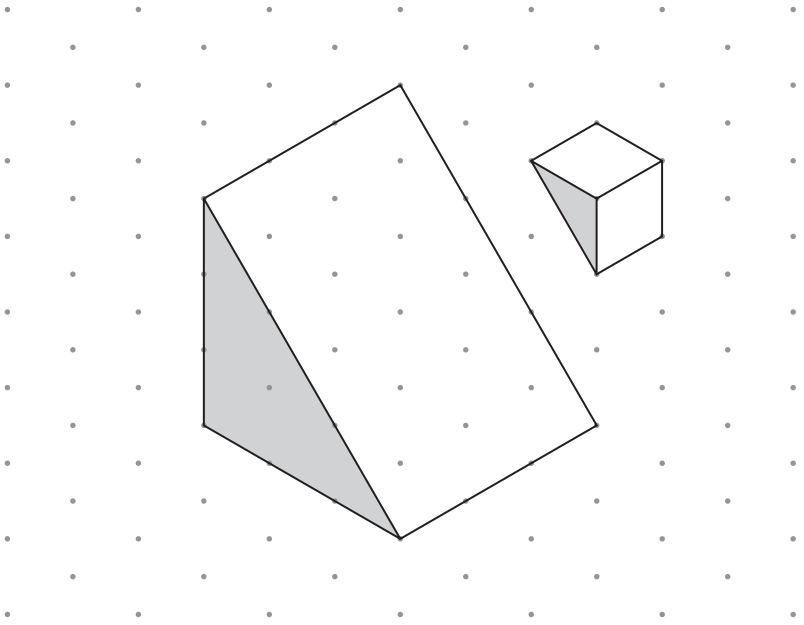

Look at the two triangular prisms.

Isometric grid

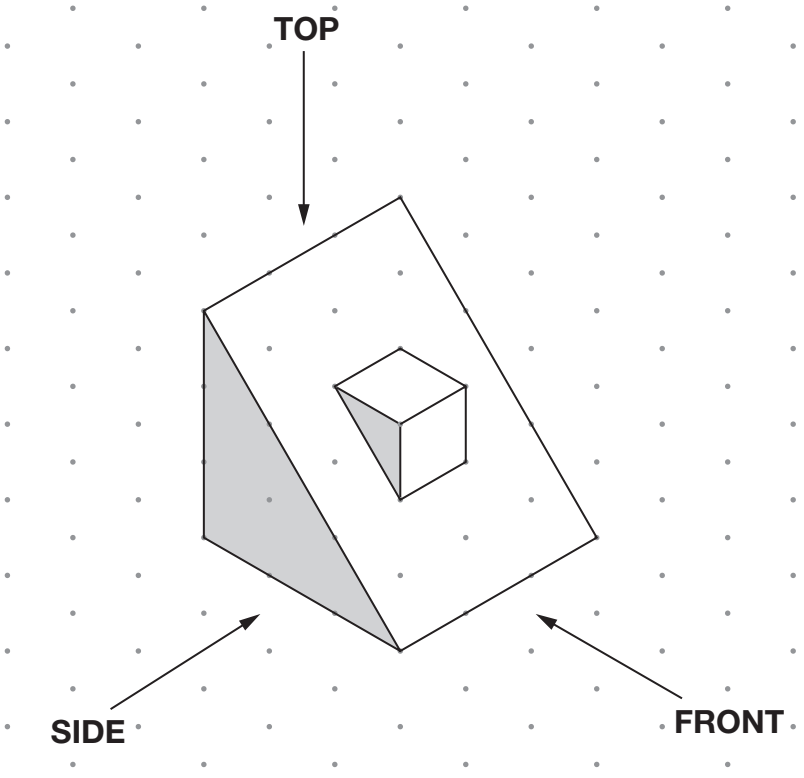

They are joined to make the new shape below.

Isometric grid

Sourced from SATs-Papers.co.uk http://www.SATs-Papers.co.uk

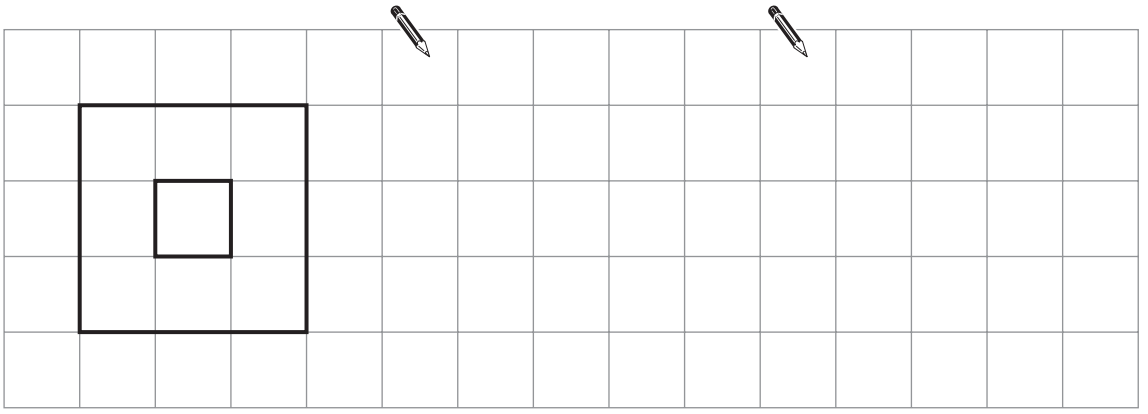

Complete the views of the new shape on the grid.

The first one is done for you.

View from the **TOP** | View from the **FRONT** | View from the **SIDE**

Square grid

2 marks

3. I am thinking of a number.

My number is a **multiple of 6**

What **three other numbers** must my number be a multiple of?

_____ , _____ and _____

1 mark

Sourced from SATs-Papers.co.uk http://www.SATs-Papers.co.uk

4. There are **25 pupils** in a class.

The table shows information about their test results in maths and English.

		English		
		Level 5	Level 6	Level 7
maths	Level 5	0	1	1
	Level 6	2	7	0
	Level 7	2	1	4
	Level 8	0	1	6

(a) How many pupils had the **same level** in both maths and English?

_____

1 mark

(b) How many pupils had a **higher** level in **maths** than in English?

_____

1 mark

Sourced from SATs-Papers.co.uk http://www.SATs-Papers.co.uk

5.

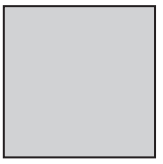

The diagram shows a square with a **perimeter** of **12cm**.

Not drawn accurately

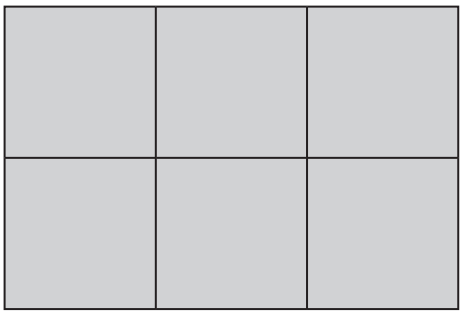

Six of these squares fit together to make a rectangle.

Not drawn accurately

What is the **area** of the **rectangle**?

You **must** give the correct unit with your answer.

1 mark

1 mark

Sourced from SATs-Papers.co.uk http://www.SATs-Papers.co.uk

6. The table shows whether pupils in a class walk to school.

	Walk to school	Do **not** walk to school
Boys	2	8
Girls	5	10

(a) What percentage of the **boys** walk to school?

_____ %

1 mark

(b) What percentage of the **pupils** in this class walk to school?

_____ %

2 marks

Sourced from SATs-Papers.co.uk http://www.SATs-Papers.co.uk

7. A pupil recorded the times of **23** people running the 100 metres.
The stem-and-leaf diagram shows the results.

13	6					
14	1	3	4			
14	7	7	8	9		
15	0	1	1	3	4	4
15	5	7	8	8	9	
16	2	2	4	4		

Key:

13 | 6 represents 13.6 seconds

(a) Two of the people ran the 100 metres in **14.7 seconds**.

How many of them ran the 100 metres **faster** than this?

_____ people

1 mark

(b) What was the **range** of times?

seconds

2 marks

(c) What was the **median** time?

seconds

1 mark

Sourced from SATs-Papers.co.uk http://www.SATs-Papers.co.uk

8. (a) For each sequence below, tick (✓) the correct box to show if it is **increasing**, **decreasing** or **neither**.

				increasing	decreasing	neither
$\frac{1}{2}$	$\frac{1}{3}$	$\frac{1}{4}$	$\frac{1}{5}$	☐	☐	☐
$\frac{6}{13}$	$\frac{7}{12}$	$\frac{8}{11}$	$\frac{9}{10}$	☐	☐	☐
$\frac{1}{2}$	$\frac{2}{4}$	$\frac{3}{6}$	$\frac{4}{8}$	☐	☐	☐
$\frac{3}{2}$	$\frac{4}{3}$	$\frac{5}{4}$	$\frac{6}{5}$	☐	☐	☐

2 marks

(b) A different sequence has this expression for the nth term:

$$\frac{1}{(n+1)^2}$$

Work out the first four terms in the sequence.

_____ _____ _____ _____

1 mark

Sourced from SATs-Papers.co.uk http://www.SATs-Papers.co.uk

9. Find the value of x

$$6 + 2x = x - 6$$

$x =$ _____

2 marks

10. Work out

$$\frac{1 \times 2 \times 3 \times 4 \times 5}{1 \times 2 \times 3} =$$ _____

1 mark

$$\frac{(1 \times 2 \times 3 \times 4 \times 5)^2}{(1 \times 2 \times 3)^2} =$$ _____

1 mark

Sourced from SATs-Papers.co.uk http://www.SATs-Papers.co.uk

11.

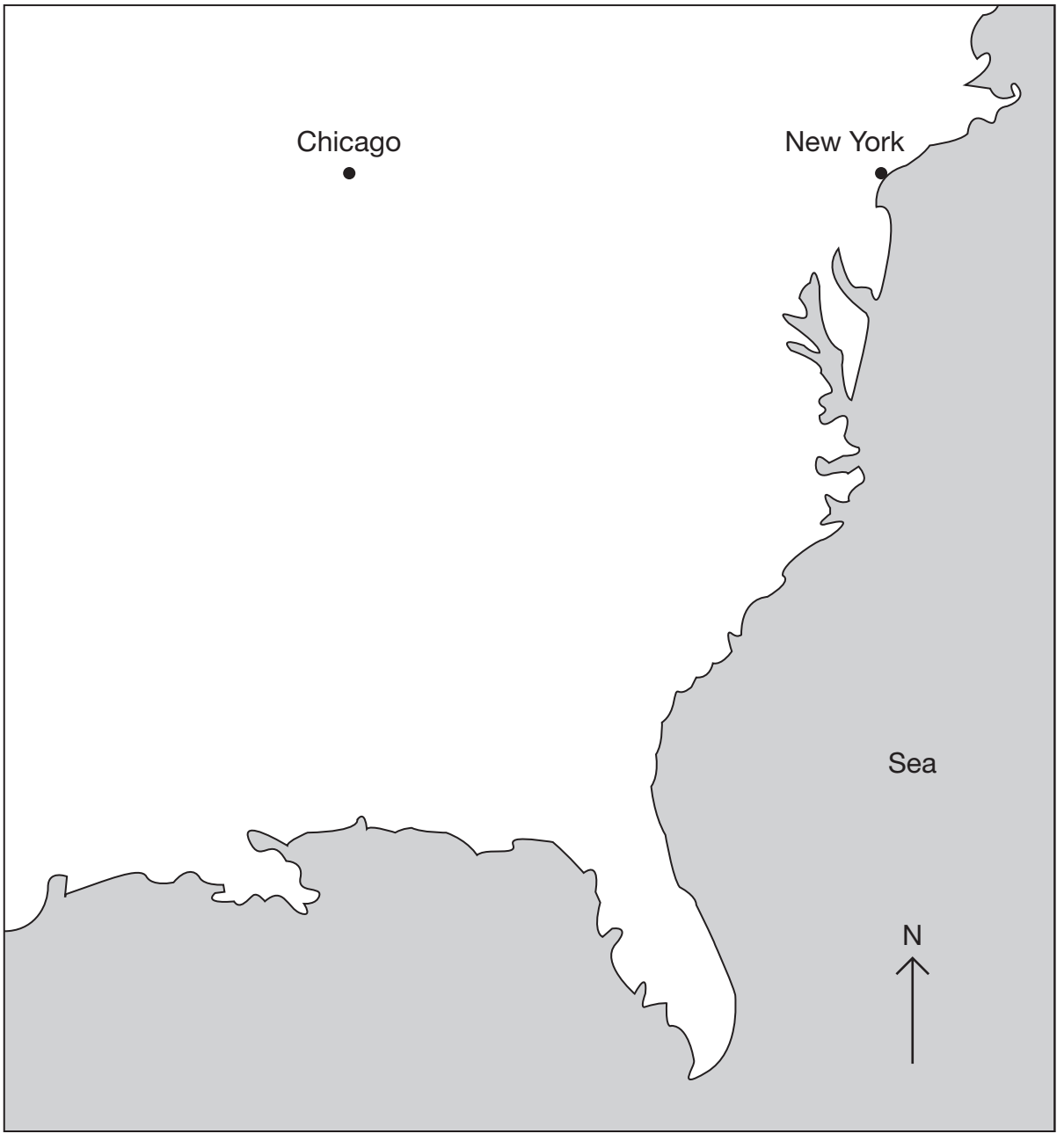

This map of part of America shows Chicago and New York.

The scale is **1cm to 100 miles**.

Atlanta is further south than both Chicago and New York.

It is **710 miles** from Chicago and **850 miles** from New York.

Use accurate construction to show Atlanta on the map.

You **must** leave in your construction lines.

2 marks

Sourced from SATs-Papers.co.uk http://www.SATs-Papers.co.uk

12.

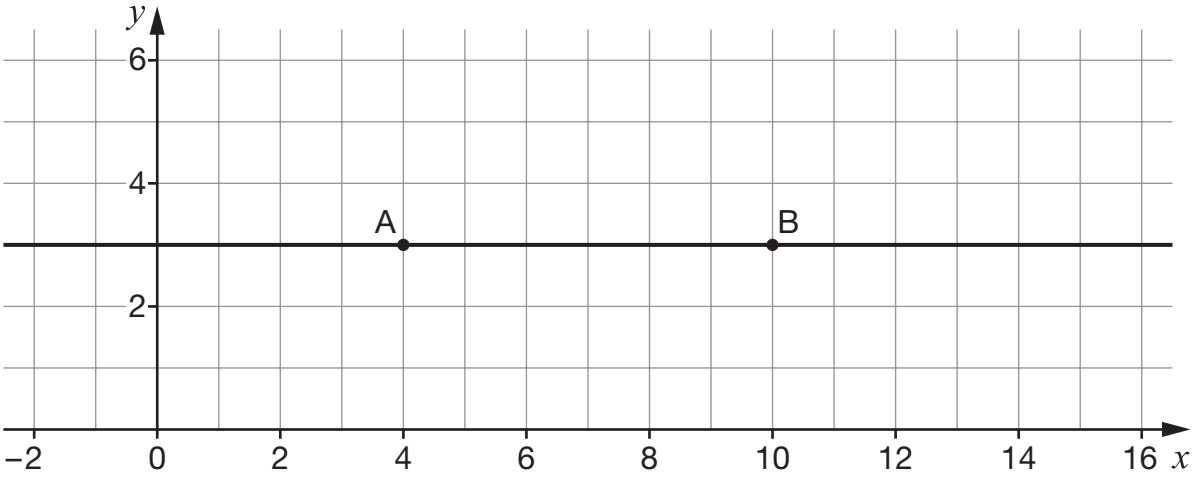

Point A has coordinates (4, 3) and point B has coordinates (10, 3)

They lie on a horizontal line.

Another point, P, lies on the **same** horizontal line.

P is **twice as far from A** as it is from B.

What could the coordinates of point P be?

There are two possible answers. Give them both.

(_____ , _____) or (_____ , _____)

2 marks

Sourced from SATs-Papers.co.uk http://www.SATs-Papers.co.uk

13. In this question, consider only positive values of x

Look at this function.

$p = 3x$	As x increases, p increases.

For each function below, tick (✓) the correct box.

$q = x - 2$	As x increases,	☐ q increases	☐ q decreases
$r = \frac{1}{2}x$	As x increases,	☐ r increases	☐ r decreases
$s = 2 - x$	As x increases,	☐ s increases	☐ s decreases
$t = \frac{1}{x}$	As x increases,	☐ t increases	☐ t decreases

2 marks

Sourced from SATs-Papers.co.uk http://www.SATs-Papers.co.uk

14.

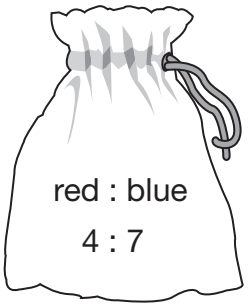

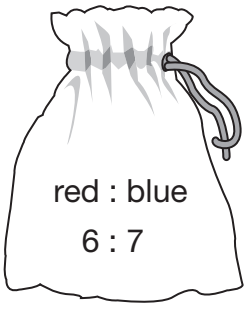

In a bag, there are **red** and **blue** cubes in the ratio **4 : 7**

I add **10 more red cubes** to the bag.

Now there are **red** and **blue** cubes in the ratio **6 : 7**

How many **blue** cubes are in the bag?

_____

2 marks

Sourced from SATs-Papers.co.uk http://www.SATs-Papers.co.uk

15. (a) A straight line goes through the points (0, 1), (2, 5) and (4, 9)

The equation of the straight line is $y = 2x + 1$

Is the point (7, 12) on this straight line?

☐ Yes ☐ No

Explain your answer.

1 mark

(b) A **different** straight line goes through the points (0, 1), (2, 7) and (4, 13)

Write the equation of this straight line.

_____

1 mark

Sourced from SATs-Papers.co.uk http://www.SATs-Papers.co.uk

16. (a) Explain why $\sqrt{89}$ must be between 9 and 10

1 mark

(b) $\sqrt{389}$ is also between two consecutive whole numbers.

What are the two numbers?

_____ and _____

1 mark

17. Here are the rules of a game.

> Each person chooses heads or tails at random, then a coin is thrown.
>
> People who choose the side shown by the coin are left in the game.
>
> The rest are out of the game.

If a group of **1000 people** are going to play this game, how many people might you expect to be left in the game after **5 throws**?

_____ people

2 marks

Sourced from SATs-Papers.co.uk http://www.SATs-Papers.co.uk

18.

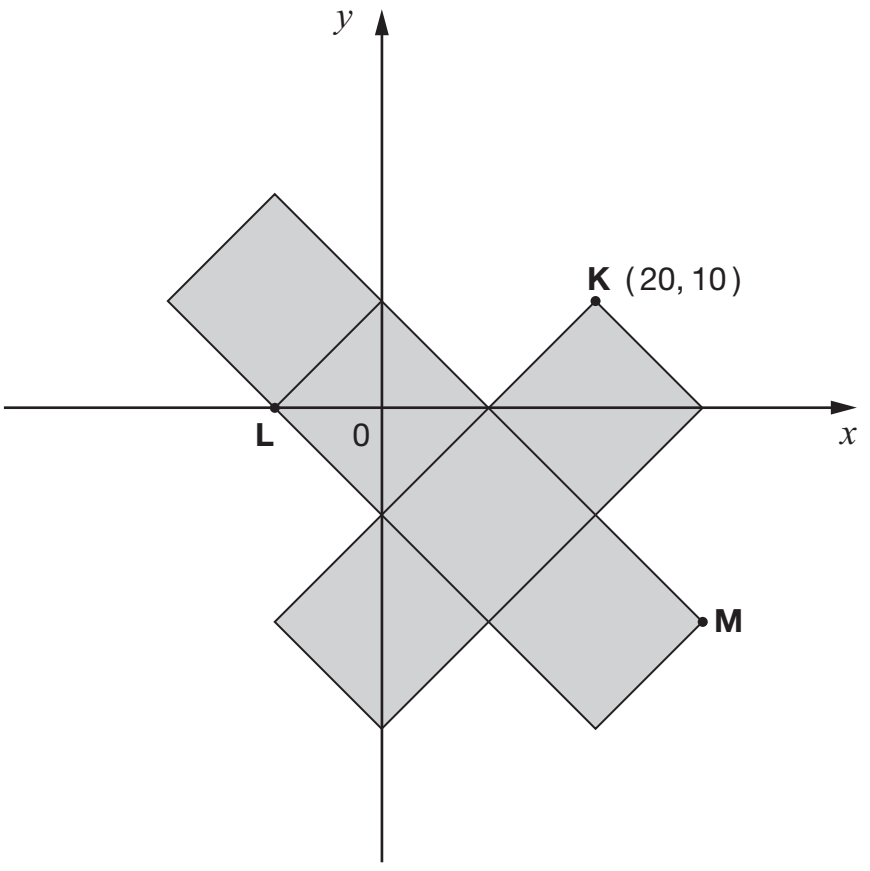

The diagram shows the net of a cube made of 6 squares.

Not drawn accurately

K is the point **(20, 10)**

What are the coordinates of the points **L** and **M**?

L is (_____ , _____) _____ 1 mark

M is (_____ , _____) _____ 1 mark

Sourced from SATs-Papers.co.uk http://www.SATs-Papers.co.uk

19. (a) Ed writes:

$$\frac{1}{2} \text{ of } 10^3 = 5^3$$

Show why Ed is **wrong**.

1 mark

(b) Sasha writes:

$$\frac{1}{2} \text{ of } 6 \times 10^8 = 3 \times 10^4$$

Show why Sasha is **wrong**.

1 mark

(c) Work out $\frac{1}{2}$ **of** 1.65×10^6

Give your answer in **standard form**.

2 marks

Sourced from SATs-Papers.co.uk http://www.SATs-Papers.co.uk

20. Jane and Delia work together.

Delia's pay is exactly **twice** as much as Jane's.

They are each going to get a pay increase.

(a) If they each get a **pay increase of £2000**, tick (✓) the true statement below.

- [ ] Delia's pay will be more than twice as much as Jane's.
- [ ] Delia's pay will be exactly twice as much as Jane's.
- [ ] Delia's pay will be less than twice as much as Jane's.
- [ ] There is not enough information to tell.

1 mark

(b) If instead they each get a **5% pay increase**, tick (✓) the true statement below.

- [ ] Delia's pay will be more than twice as much as Jane's.
- [ ] Delia's pay will be exactly twice as much as Jane's.
- [ ] Delia's pay will be less than twice as much as Jane's.
- [ ] There is not enough information to tell.

1 mark

Sourced from SATs-Papers.co.uk http://www.SATs-Papers.co.uk

21. Look at this factorisation.

$$x^2 + 5x + 6 = (x + 2)(x + 3)$$

Write numbers to make a correct factorisation below.

$$x^2 + 7x + \_\_\_\_\_ = (x + \_\_\_\_\_)(x + \_\_\_\_\_)$$

1 mark

Now write **different** numbers to make a correct factorisation.

$$x^2 + 7x + \_\_\_\_\_ = (x + \_\_\_\_\_)(x + \_\_\_\_\_)$$

1 mark

Sourced from SATs-Papers.co.uk http://www.SATs-Papers.co.uk

22.

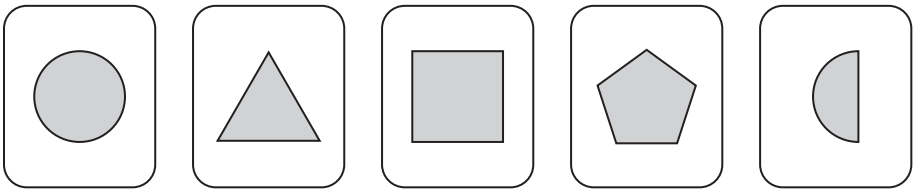

Dario has five cards showing different shapes.

He is going to mix them up, then take out one card at random.

Then he is going to take out a second card without replacing the first card.

(a) What is the probability that he will take out **the square first and then the circle**?

2 marks

(b) What is the probability that he will take out the **square** and the **circle**, in **either order**?

1 mark

Sourced from SATs-Papers.co.uk http://www.SATs-Papers.co.uk

23.

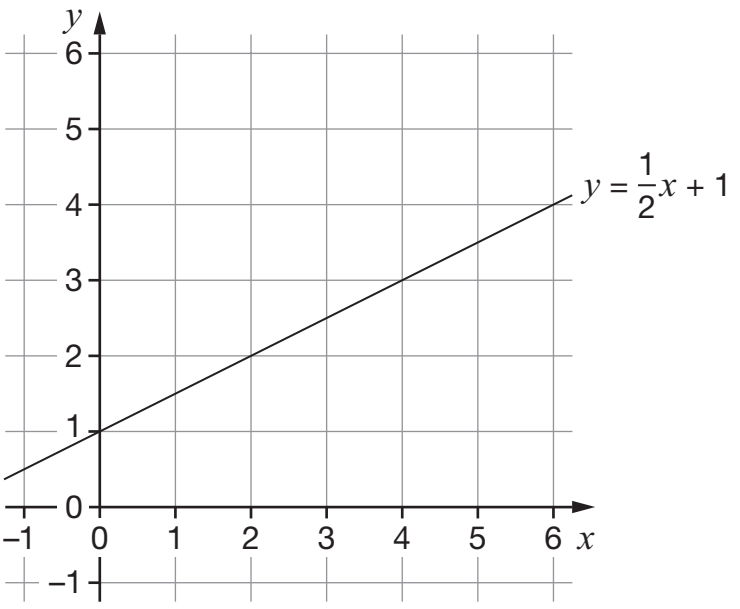

The graph shows the straight line with equation $y = \frac{1}{2}x + 1$

(a) For each point in the table, tick (✓) the correct box to show if it is **above** the line, **on** the line or **below** the line.

The first one is done for you.

Point	**Above** the line	**On** the line	**Below** the line
(6, 3)			✓
(8, 5)			
(100, 60)			
(–4, –3)			

2 marks

(b) Write the equation of a different straight line that is always **below** the line with equation $y = \frac{1}{2}x + 1$

1 mark

Sourced from SATs-Papers.co.uk http://www.SATs-Papers.co.uk

24. Each expression below represents either a length, an area or a volume.

a, b and c all represent lengths.

For each expression, tick (✓) the correct one.

The first one is done for you.

$$2a + c$$

☑ length ☐ area ☐ volume

$$3ab$$

☐ length ☐ area ☐ volume

$$4a(b + c)$$

☐ length ☐ area ☐ volume

$$a^2b$$

☐ length ☐ area ☐ volume

2 marks

Sourced from SATs-Papers.co.uk http://www.SATs-Papers.co.uk

25.

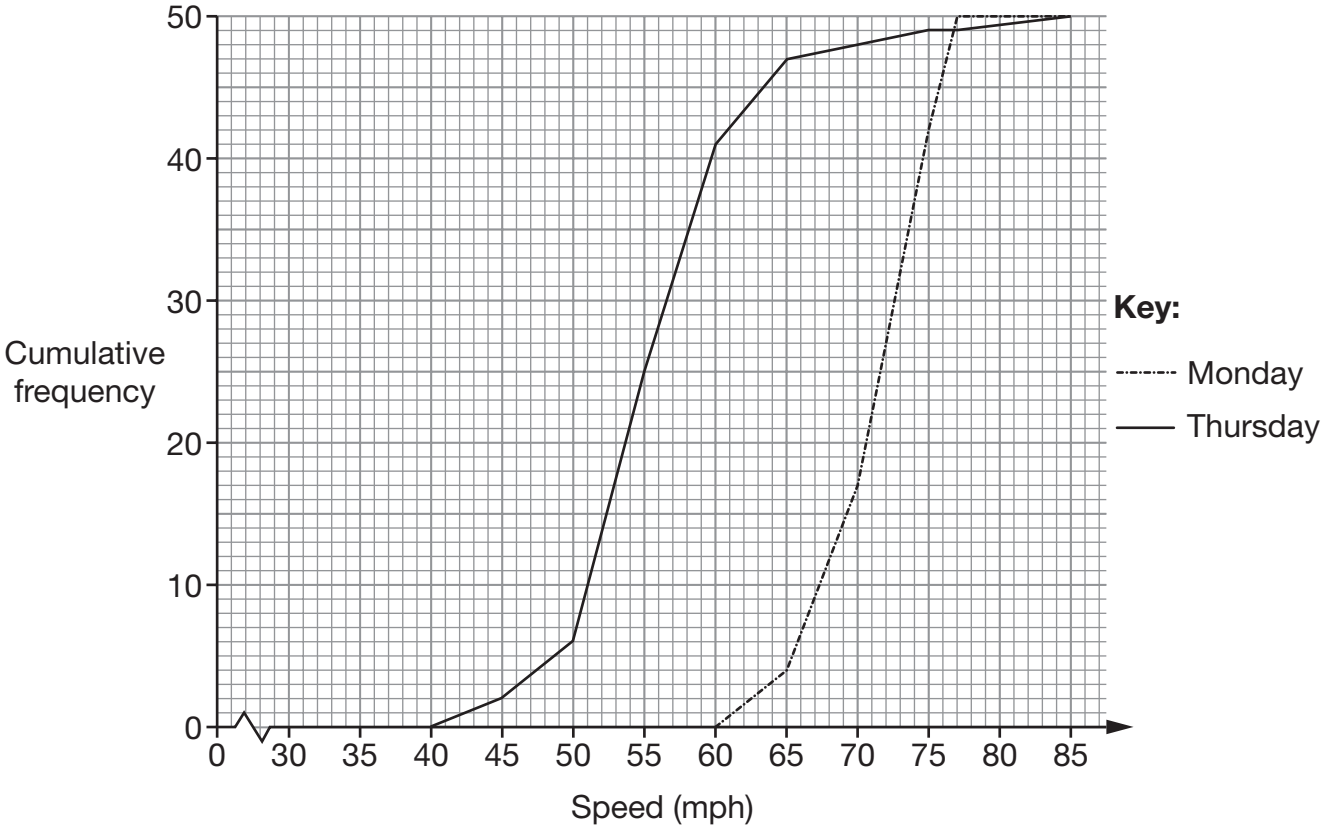

The cumulative frequency diagram shows the speeds of cars on a motorway on a Monday and a Thursday.

(a) The speed limit is **70 mph**.

On **Monday**, about what proportion of these cars were going faster than the speed limit?

1 mark

(b) On one of the days, it rained all day.

Which day is this more likely to be?

☐ Monday ☐ Thursday

Explain your answer.

1 mark

Sourced from SATs-Papers.co.uk http://www.SATs-Papers.co.uk

26. Look at this information about a pair of numbers, k and n

$$k < n$$

and $$k^2 > n^2$$

Give an example of what the numbers could be.

$k =$ _____ $n =$ _____ _____

1 mark

27. I think of two numbers, x and y

$x - y$ is **half** of $x + y$

Write x in terms of y

$x =$ _____ _____

2 marks

Sourced from SATs-Papers.co.uk http://www.SATs-Papers.co.uk

END OF TEST

Sourced from SATs-Papers.co.uk http://www.SATs-Papers.co.uk

END OF TEST

© Qualifications and Curriculum Authority 2008
Sourced from SATs-Papers.co.uk
QCA/08/3293 (Pupil pack)
QCA/08/3286 (Mark scheme pack)
http://www.SATs-Papers.co.uk
282673