Topic: 8.1 Sketching Views of Objects	Name: _____ Class: Math 8 Date: _____
Questions/Main Ideas:	Notes:
Learning Intention:	Draw the front, top, and side views of objects from models and drawings. Draw an object and its views using square dot paper. Use linking cubes if it helps. Label the views. 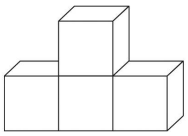 Sketch front, top, right side and left side. 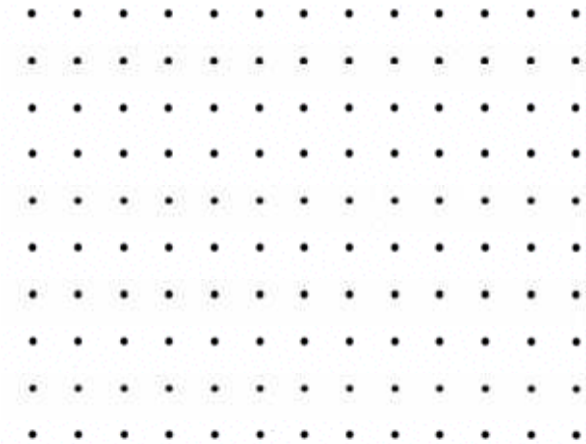
Isometric means *"equal measure"*	<u>Isometric View</u>: Shade the faces to give it a 3-dimensional view. Try sketching a cube 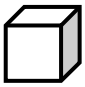 → 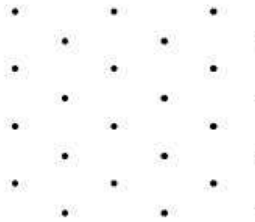
Something challenging	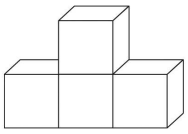 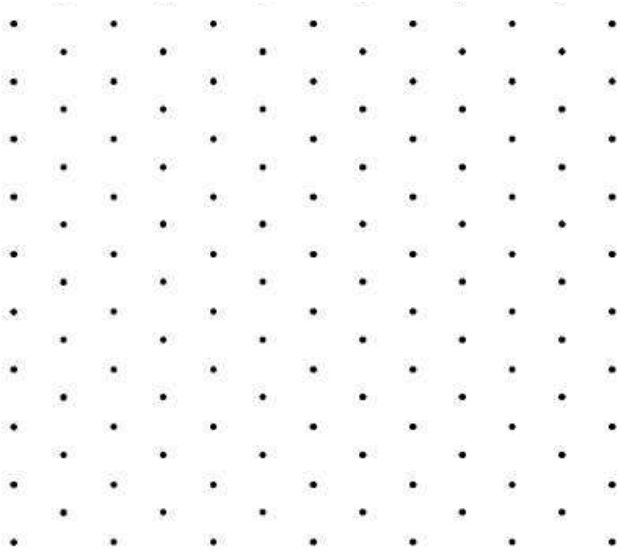

	Draw the front, top, and side views. 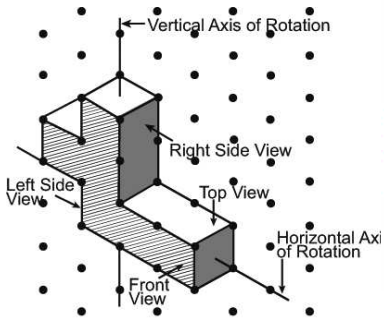 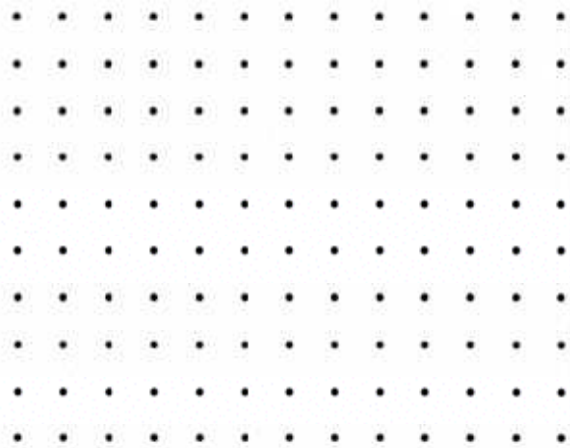 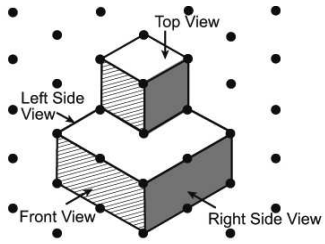 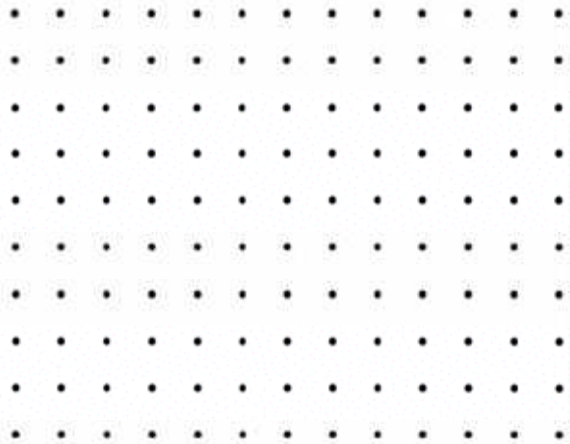 **Draw the isometric view of these objects. (use linking cubes)** 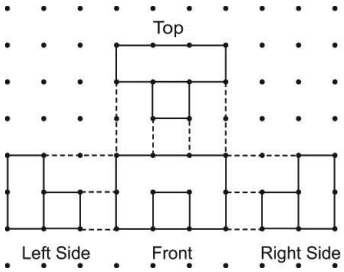 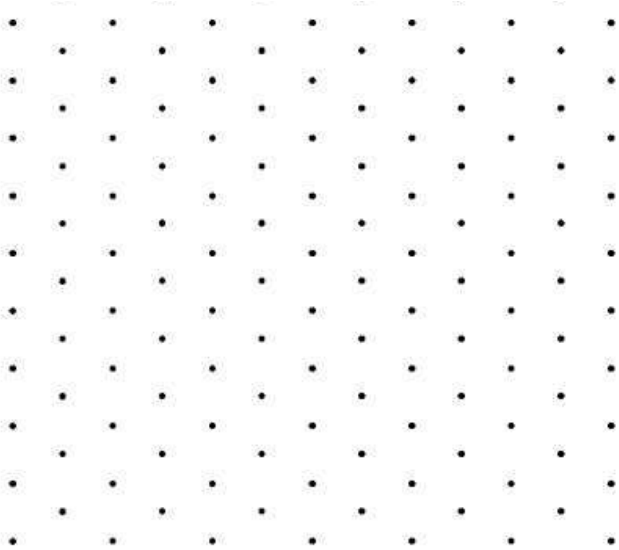
Next Step:	**p 437 # 4, 7, 8, 9, 10**