Reviewing Place Value with Decimals

Home Link 3-1

NAME DATE TIME

SRB 111

1. Record two decimals that are equivalent to each decimal below.

   a. 0.2 _____ **b.** 0.13 _____

   c. 2.145 _____ **d.** 7.06 _____

2. Compare using <, >, or =.

   a. 0.05 ____ 0.050 **b.** 0.05 ____ 0.5 **c.** 0.503 ____ 0.53

3. Explain why the zeros are necessary in 10.03 but not in 0.350.

   _____

   _____

   _____

   _____

4. Circle the numbers that are equivalent.

   0.21 0.021 0.201 0.210 0.0021

5. Cross out the names that do not belong. Add two names to each box.

a.

0.23
$(2 * \frac{1}{10}) + (3 * \frac{1}{100})$
$(2 * \frac{1}{100}) + (3 * \frac{1}{1{,}000})$
$(2 * 0.01) + (3 * 0.001)$
$\frac{23}{100}$
$0.23 * 1$

b.

10.045
$(1 * 10) + (4 * 0.01) + (5 * 0.001)$
$\frac{10{,}045}{1{,}000}$
$\frac{10{,}045}{10{,}000}$
$10{,}045 * 0.01$
$10{,}045 * 1$

Copyright © McGraw-Hill Education. Permission is granted to reproduce for classroom use.

Practice

6. $6 \div \frac{1}{2} =$ _____

7. $2 \div \frac{1}{4} =$ _____

8. $5 \div \frac{1}{3} =$ _____

Decimals on the Number Line

Home Link 3-2

NAME DATE TIME

SRB 112

Fido the flea is at it again. He starts at 0 and wants to go to the Flea Fair at 0.28 on the number line. Hop Set 1 takes a total of 10 hops to reach 0.28. Hop Set 2 takes a total of 28 hops to reach 0.28. Remember that the size of Fido's hops are always 1 tenth, 1 hundredth, or 1 thousandth.

1. Show the two different hop sets on the number lines below.

Hop Set 1:

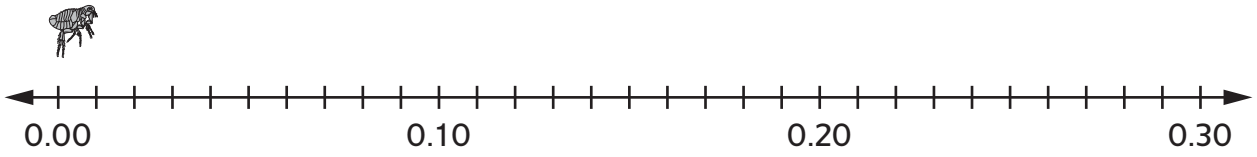

Hop Set 2:

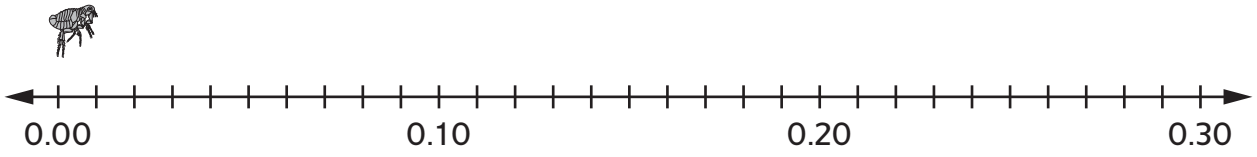

2. Write a number sentence to represent each hop set to 0.28.

Hop Set 1: _____

Hop Set 2: _____

3. **a.** Write 3.48 in expanded form as the sum of multiplication with decimals.

_____

b. Write a number between 3.48 and 3.49. _____

c. Explain how the expanded form of the number you wrote for Part b would be similar to the expanded form of 3.48 you recorded for Part a.

_____

_____

4. Circle the numbers below that are between 8.032 and 8.033.

8.035 8.03024 8.0323 8.0329 8.0335 8.032222

Practice

Insert <, >, or = to make each number sentence true.

5. 3.4 ____ 3.40

6. 17.062 ____ 17.006

7. 12.405 ____ 12.41

Copyright © McGraw-Hill Education. Permission is granted to reproduce for classroom use.

Great Accomplishments in Sports

Home Link 3-3

NAME DATE TIME

SRB 118-128

1. Geoffrey Mutai (Kenya) set the record for the New York City Marathon in 2011. His time was 2 hours, 5.10 minutes.
In 2013, he won the marathon again with a time of 2 hours, 8.40 minutes.

How much faster was Mutai's time in 2011 than in 2013? _____

2. At the 1908 Olympics, Erik Lemming (Sweden) won the javelin throw. He threw the javelin 54.82 meters. He won again in 1912 with a throw of 60.64 meters.

How much longer was his 1912 throw than his 1908 throw? _____

3. At the 1984 Olympics, Gregory Louganis (United States) won a gold medal in men's springboard diving.
To calculate a diver's final score, the average scores from 11 dives are added.

Dive #1	Dive #2	Dive #3	Dive #4	Dive #5	Dive #6	Dive #7	Dive #8	Dive #9	Dive #10	Dive #11
47.52	53.01	44.16	40.32	68.88	81.00	85.56	77.40	71.1	93.06	92.40

What was Louganis's winning final score? _____

4. Driver Buddy Baker (Oldsmobile, 1980) holds the record for the fastest winning speed in the Daytona 500. His speed was 177.602 miles per hour. Bill Elliott (Ford, 1987) has the second-fastest winning speed. Elliott's speed was 1.339 miles per hour slower than Baker's speed.

What was Elliott's speed? _____

Practice

5. $\frac{4}{5} \div \frac{1}{2} =$ _____

6. $\frac{3}{4} \div \frac{2}{3} =$ _____

7. $\frac{5}{6} \div \frac{1}{4} =$ _____

8. $\frac{2}{3} \div \frac{3}{4} =$ _____

Copyright © McGraw-Hill Education. Permission is granted to reproduce for classroom use.

Decimal-Multiplication Review

Home Link 3-4

NAME DATE TIME

SRB 134-138

Use estimation to solve Problems 1–2.

1. Carlos is building a flower bed that is 13.2 m by 6.75 m.
When he multiplied, Carlos got 89100.
Show where he should place the decimal point _____

2. Stephanie says 1.95 ∗ 6.6 = 12.87.
Dante says the answer is 128.7. Who is right? _____
Explain how an estimate might help you decide.

_____

For Problems 3–5, record a number sentence to show how you estimated. Then use the U.S. traditional multiplication algorithm to solve. Use your estimate to check your work.

3. 3.4 ∗ 3.29

Estimate: _____

Answer: _____

4. 70.1 ∗ 4.8

Estimate: _____

Answer: _____

5. Mr. Murphy is building a fence. He bought 7 packages of wooden fencing.
One package costs $56.45. How much do they cost all together?

Estimate: _____

Number model: _____ Solution: _____

Try This

6. Dr. Goode prescribes 0.2 gram of cold medicine for Donald. This medicine comes in tablets that are 0.05 gram or 0.5 gram. Should Donald take 4 of the 0.5 gram tablets or 4 of the 0.05 gram tablets? _____

How do you know? _____

Practice

Compare with >, <, or =.

7. −7 ____ −3
8. 4 ____ −4
9. 0 ____ −3
10. −2 ____ −5

Copyright © McGraw-Hill Education. Permission is granted to reproduce for classroom use.

Long Division

Home Link 3-5

NAME DATE TIME

SRB 149-150

Solve each problem.
Write a number sentence to show how you checked your answer.

① 38)966

Check: _____

② 43)5,938

Check: _____

Fill in the missing numbers.

③

```
              8  3 R5
41 )3 , 4 0 8
    − 3   □ □
          □ □  8
      − 1 2  □
             □
```

④

```
              6  9 R □
34 )2 , 3 4 9
    − □   □ □
          □ □  9
      − □ □ □
             3
```

⑤ There are about 1,575 beads in a large economy-size tub at the craft store. There are 49 different colors. If the colors are distributed equally, about how many beads of each color are there? _____

⑥ The book *The Phantom Tollbooth* by Norton Juster (Random House, 1961) has 42,156 words. It is 256 pages long. On average, how many words are on each page? _____

Practice

⑦ ____ $= \frac{3}{4} * \frac{2}{3}$

⑧ $\frac{4}{5} * \frac{1}{8} =$ ____

⑨ $9\frac{2}{7} * \frac{3}{5} =$ ____

⑩ ____ $= \frac{1}{3} * \frac{2}{9}$

Copyright © McGraw-Hill Education. Permission is granted to reproduce for classroom use.

Decimal Division

Home Link 3-6

NAME DATE TIME

(1) Put the decimal point in the correct position in each quotient.
Use multiplication to check your answer.

SRB 151-154

a. 219.96 ÷ 3.9 = 5 6 4 Check: _____

b. 3.5724 ÷ 0.52 = 6 8 7 Check: _____

c. 2.346 ÷ 6.8 = 3 4 5 Check: _____

d. 1.6965 ÷ 1.95 = 0 8 7 Check: _____

Divide and check.

(2) $0.72\overline{)5.976}$

Check: _____

(3) $1.6\overline{)7.712}$

Check: _____

(4) Jaime has 3 cups of berries. Each fruit-and-yogurt parfait he makes contains 0.4 cup of berries. How many parfaits can he make?

Number sentence: _____ Solution: _____

Check: _____

Practice

(5) GCF (10, 3) = _____

(6) GCF (12, 24) = _____

(7) GCF (100, 80) = _____

(8) GCF (18, 42) = _____

Copyright © McGraw-Hill Education. Permission is granted to reproduce for classroom use.

Decimal Operations

Home Link 3-7

NAME DATE TIME

SRB 117

Margaret is making a pair of purple pajama pants for her daughter Marie.

To figure out how much purple fabric she needs, Margaret must do the following:

- Measure the length from Marie's waist to her ankle.
- Double this measurement.
- Add 12 inches.

1. From waist to ankle, Marie measures 33 inches.

   How many inches of the purple fabric does Margaret need? _____

2. Cloth is sold in yards. How many yards of purple fabric will Margaret buy? Explain why your answer makes sense.

   _____

   _____

   _____

3. The purple fabric costs $5.50 per yard. The tax added to Margaret's bill is $1.23.

   How much does Margaret spend on the fabric? _____
   Show your work.

4. Margaret pays with a $20 bill. How much change does she receive? _____

Bring in examples of how percents are used in the world around us. You can write down, cut out, or print examples from newspapers, television, the Internet, and so on. We will collect these in a Percent Museum.

Practice

Find the LCM.

5. LCM (8, 12) = _____
6. LCM (4, 14) = _____
7. LCM (10, 15) = _____
8. LCM (9, 12) = _____

Copyright © McGraw-Hill Education. Permission is granted to reproduce for classroom use.

Shading Percents

Home Link 3-8

NAME DATE TIME

SRB 56-57

(1) A recent survey investigated whether Summit Middle School students prefer to wear school uniforms. Here are the results:

- 63 percent prefer school uniforms.
- 32 percent do not prefer school uniforms.
- 5 percent do not have a preference.

Shade each percent on the grids below. Record the decimal and fraction equivalents.

Prefer Uniforms

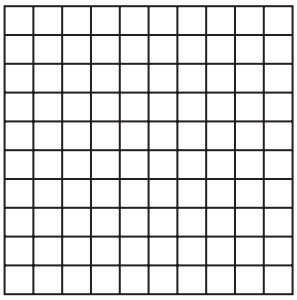

63%

Decimal: _____

Fraction: _____

Do NOT Prefer Uniforms

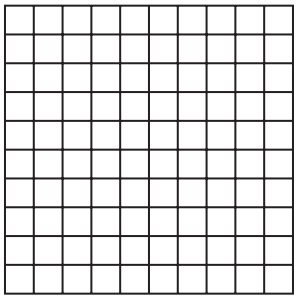

32%

Decimal: _____

Fraction: _____

No Preference

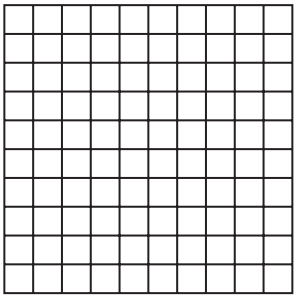

5%

Decimal: _____

Fraction: _____

(2) Teresa was designing a game to play at lunchtime with her friends. She wanted to know which number on a die is the luckiest. She rolled a die 50 times. The die landed showing the number five 20 times. She claimed she rolled a five 20% of the time.

a. Explain her mistake. _____

_____

b. For what percent of her 50 rolls did she roll a five? _____

c. How did you get your answer for Part b?

_____

Practice

(3) 14.7 − 13.2 = _____

(4) 4.52 − 3.5 = _____

(5) 1.2 − 0.006 = _____

(6) 3.424 − 3.006 = _____

Copyright © McGraw-Hill Education. Permission is granted to reproduce for classroom use.

Solving Percent Problems

Home Link 3-9

NAME DATE TIME

SRB 56-58

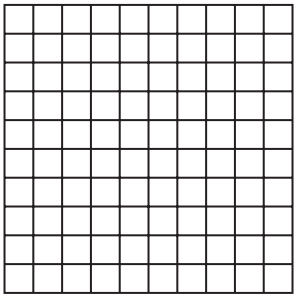

1 **a.** Shade in the grid to represent that 2 out of every 10 moviegoers buy their tickets ahead of time.

b. What fraction of moviegoers buy their tickets ahead of time? _____

c. What percent of moviegoers buy their tickets ahead of time? _____

d. If 200 people go to the movies, how many would buy their tickets ahead of time? _____

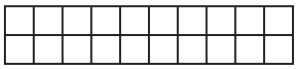

2 **a.** Shade in the grid to represent that 11 out of every 20 people prefer watching movies at home instead of watching them at the theater.

b. What fraction of people prefer to watch movies at home? _____

c. What percent of people prefer to watch movies at home? _____

d. If 60 people are asked, how many prefer to watch movies at home? _____

3 **a.** 10% of 60: _____ **b.** 25% of 80: _____

c. Explain how you found the answer to Part b.

_____

_____

4 **a.** Write $\frac{9}{10}$ as a percent. _____ **b.** Write $\frac{2}{5}$ as a percent. _____

Practice

Find the median.

5 109, 121, 134, 115, 146 _____ 6 11, 17, 22, 13, 35, 27 _____

Copyright © McGraw-Hill Education. Permission is granted to reproduce for classroom use.

Percents as Ratios

Home Link 3-10

NAME DATE TIME

SRB 59, 64

①

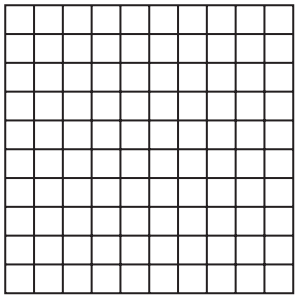

Fill in the missing numbers and shade the grid.

Fraction: _____

Decimal: _____

Percent: _____%

Ratio: 35 : 100

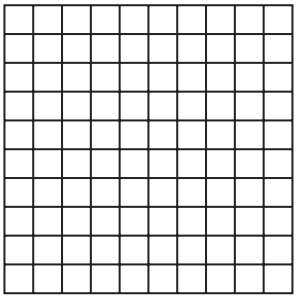

Fraction: _____

Decimal: _____

Percent: _____%

Ratio: 52 : 100

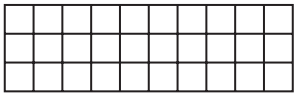

Fraction: _____

Decimal: _____

Percent: _____%

Ratio: 40 : 100

Use ratio/rate tables to solve each problem.

② Kiese has read 80% of his library book.
The book has 200 pages.
How many pages has he read?

_____

③ A bakery donated 30 loaves of bread to a homeless shelter. That was 25% of the loaves they made that morning. How many loaves did they make that morning?

_____

Practice

Write an equivalent ratio.

④ 2 : 3 _____

⑤ 5 : 6 _____

⑥ 3 : 9 _____

⑦ 14 : 20 _____

Copyright © McGraw-Hill Education. Permission is granted to reproduce for classroom use.

Tiger Facts

Home Link 3-11

NAME DATE TIME

Solve.

SRB 59-64

1. Tigers have a hunting success rate of about 10%.
A tiger successfully hunts 4 times in one week.
How many attempts did the tiger make? _____

2. A Bengal tiger's tail is around 30% of its total length.
The total length of one Bengal tiger's tail is 96 cm.
Around how long is the tiger? _____

3. At the start of the 20th century, there were about 100,000 tigers in the wild.
In 2014, there were about 3,200.
By about what percent did the tiger population decrease? _____

4. Tiger cubs are around 2 years old when they leave their mothers.
In the wild, tigers live about 11 years.
About what percent of their lives do tigers spend with their mothers? _____

Try This

5. About 5,000 tigers live in captivity in the United States.
About 10% of these tigers live in reputable zoos.
Around how many of these tigers DO NOT live in reputable zoos? _____

Practice

Compare using >, <, or =.

6. 2.58 ____ 2.576

7. $\frac{5}{6}$ ____ $\frac{8}{9}$

8. $\frac{7}{8}$ ____ 0.875

9. $\frac{4}{7}$ ____ 0.59

Copyright © McGraw-Hill Education. Permission is granted to reproduce for classroom use.

Box Plots

Home Link 3-12

NAME DATE TIME

Fill in the blanks about a five-number summary you could use to make a box plot.

SRB 301-302

1. These five numbers divide the data into four _____.
2. What can you NOT tell from a box plot? _____

_____

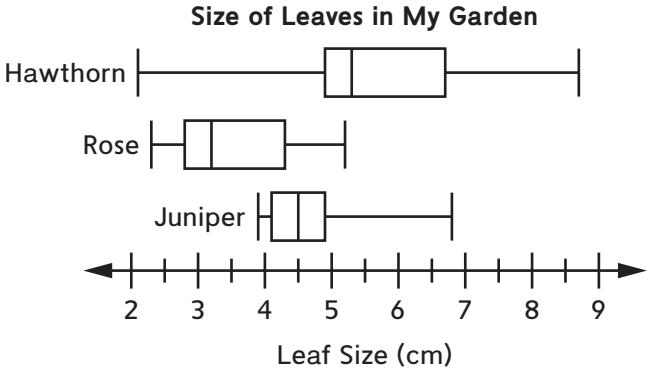

Use the box plot to answer the questions in Problems 3–5.

3. Half of the juniper leaves are longer than what measurement? _____
4. Which plant has the shortest leaves?

   How do you know?

_____

_____

5. Which type of leaf varies the most in length? _____

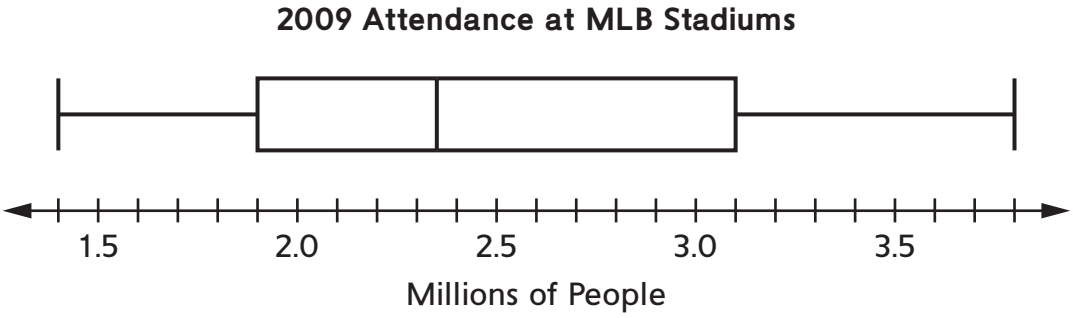

Use the box plot to answer the questions in Problems 6–7.

6. The middle 50% of attendance at MLB stadiums is between _____ and _____ million people.
7. Which quarter of the data has the greatest range? _____

Practice

8. If 50% of a number is 14, then 100% of the number is _____.
9. If 10% of a number is 6, then 100% of the number is _____.

Copyright © McGraw-Hill Education. Permission is granted to reproduce for classroom use.

Box Plots for Olympic Medals

Home Link 3-13

NAME DATE TIME

SRB 301-302

Countries often win more than one medal at the Olympic games. Nineteen countries won more than 12 medals each at the London Olympic games in 2012. Listed below are the numbers of medals won by each of those countries.

- Gold: 1, 3, 3, 5, 6, 6, 6, 7, 7, 7, 8, 8, 11, 11, 13, 24, 29, 38, 46
- Silver: 1, 2, 3, 4, 5, 5, 5, 6, 8, 9, 10, 11, 14, 16, 17, 19, 26, 27, 29
- Bronze: 4, 5, 5, 5, 6, 7, 8, 9, 9, 11, 12, 12, 12, 14, 17, 19, 23, 29, 32

1. List the five-number summary for each type of medal.

   Gold: _____ Silver: _____

   Bronze: _____

2.

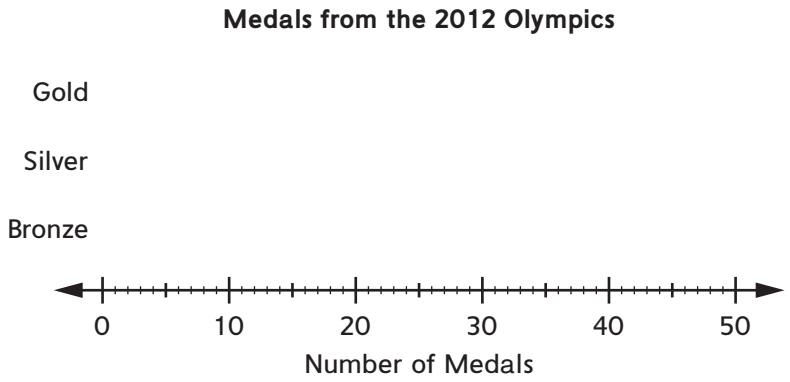

Make a box plot for each type of medal: gold, silver, and bronze. Make all three box plots, one above the other, on the number line at right.

3. List the IQR for each type of medal.

   Gold: _____ Silver: _____ Bronze: _____

4. What does the IQR tell you about the number of gold medals that were won?

   _____

   _____

Practice

Find the equivalent unit ratio.

5. 4 : 8 _____
6. 5 : 15 _____
7. 66 : 33 _____
8. 56 : 14 _____

Copyright © McGraw-Hill Education. Permission is granted to reproduce for classroom use.

Matching Histograms and Box Plots

Home Link 3-14

NAME DATE TIME

SRB 301-302

Below are two histograms and two box plots.

Histogram A

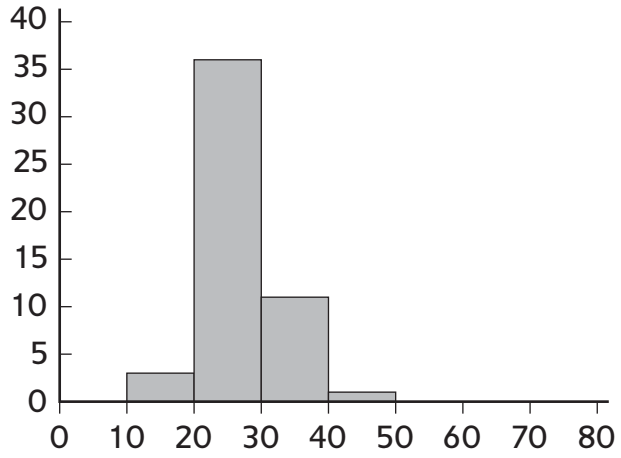

Histogram B

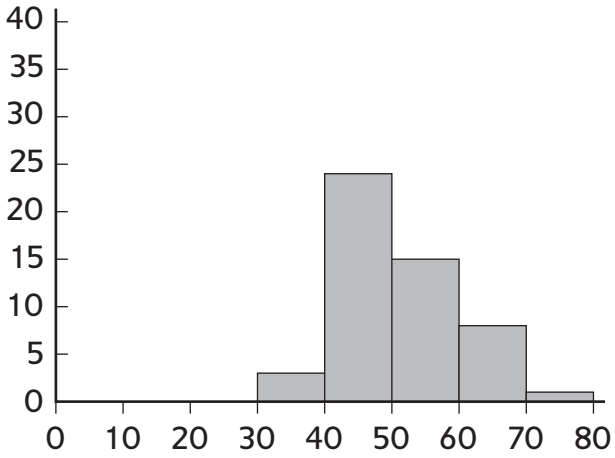

Box Plot 1

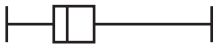

Box Plot 2

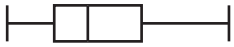

1. Box Plot _____ matches Histogram A.
2. Box Plot _____ matches Histogram B.
3. Sketch each box plot above its corresponding histogram.
4. Explain how you know which box plot matches the data shown in Histogram A.

_____

_____

5. Explain how you know which box plot matches the data shown in Histogram B.

_____

_____

Try This

6. The title Median Family Income by State (in thousands) matches Histogram _____.
7. The title Percent of Adults with College Degrees by State matches Histogram _____.

Practice

Divide.

8. $4.2 \div 2.1 =$ _____
9. $36 \div 0.6 =$ _____
10. $0.15 \div 0.05 =$ _____

Copyright © McGraw-Hill Education. Permission is granted to reproduce for classroom use.