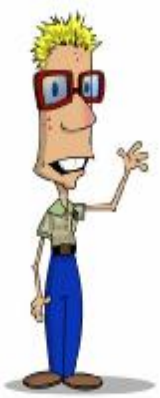

1st Year Geography Quiz

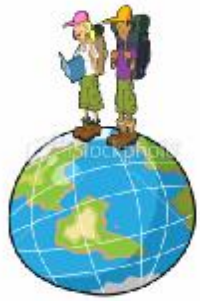

1. **What city is well-known for the Statue of Liberty and famous for its yellow taxi cabs? _____**

2. **Which volcano erupted in 79 AD destroying the city of Pompeii? _____**

3.

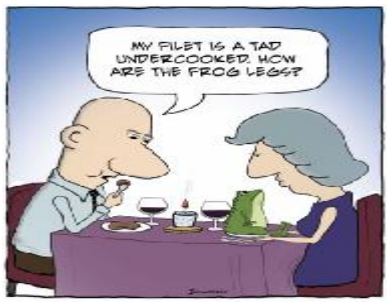

What country is home to the Eiffel Tower and famous for eating snails and frogs legs? _____

4. **Mark a city Sherlock Holmes lived and Buckingham Palace are symbols of?**
   A. Birmingham **B. Edinburgh**
   C. Manchester **D. London**

5. **What country is home to "tacos" and "burritos" and is south of the U.S.A., most people drink tequila there? _____**

6.

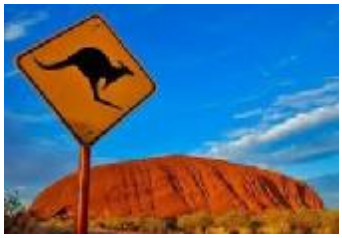

Name the country by the following.
This country is shaped like a boot where people eat spaghetti quite a lot and until recently had the Lira as its currency. _____

7. **What country is the largest island and the smallest continent and is home to Ayers Rock? _____**

8. **I am home to the Taj Mahal and my capital is New Delhi, what country am I? _____**

9. **My capital is Wellington and I am located in the South Pacific Ocean, which country am I?_____**

10.

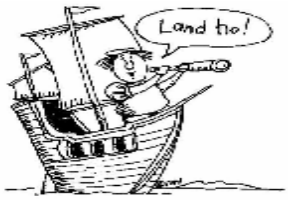

A) I am a thing. I am the second largest body of water on Earth. Columbus sailed me in 1492 – what am I? _____

    B) What country did Columbus depart from? _____

11. **Which of the following is not a city in Australia – Canberra, Adelaide, Sydney or Hamilton?_____**

12. **Which is <u>not</u> a capital of a European country – Cairo, Rome, Paris or Stockholm? _____**

13. **Cross-out the unsuitable term from these: polar bears, penguins, glaciers, mountains.**

14. **Underline the worlds largest desert. the Gobi, the Sahara, the Kalahari, the Antarctica.**

15. **Write the international code for the 2 countries where the highest point of Europe is located in.**

16. **What country is world smallest country where Latin is its official language? _____**

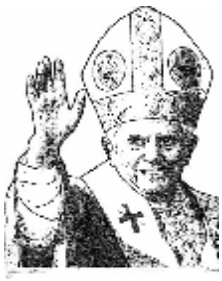

17. Match the following.

Set 1

A = Nile	**1. Russia**
B = Orinoco	**2. Egypt**
C = Lena	**3. US/Canada**
D = St Lawrence	**4. Venezuela**

Set 2

A =Mt. Everest	**1. Tanzania**
B= K2	**2. Nepal / China**
C= Mt. Kilimanjaro	**3. Himalayan Range**
D= Tatra Mountains	**4. Slovakia**

Set 3

A=Colombia	**1. Africa**
B= Fiji	**2. South America**
C= Ivory Coast	**3. Australia & Oceania**
D = Japan	**4. Asia**

Name two other continents _____ _____

Set 4

A= Madrid	**1. Peru**
B= Lisbon	**2. Spain**
C= Lima	**3. Sweden**
D= Stockholm	**4. Portugal**

18. Name three countries starting in "A" and ending in "A" (example : Albania)

_____ _____ _____

19. Name six countries/ cities starting with "B" and ending in a vowel "A, E, I, O, U"

_____ _____ _____

_____ _____ _____

19. Work in groups of 3.

i.

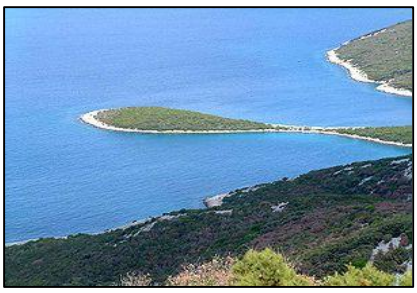

In your maps, find a peninsula in Scandinavia, SE Asia and Central America

_____ _____ _____

ii. In your map of Asia, find the largest island. _____

iii. What is the capital of Chile, Malaysia, Somalia, and Latvia?

_____ _____ _____ _____

Peninsula.