Name: _____ Date _____

Time to Draw More or Less Worksheet

Count the circles below. Draw 2 more circles in the box.

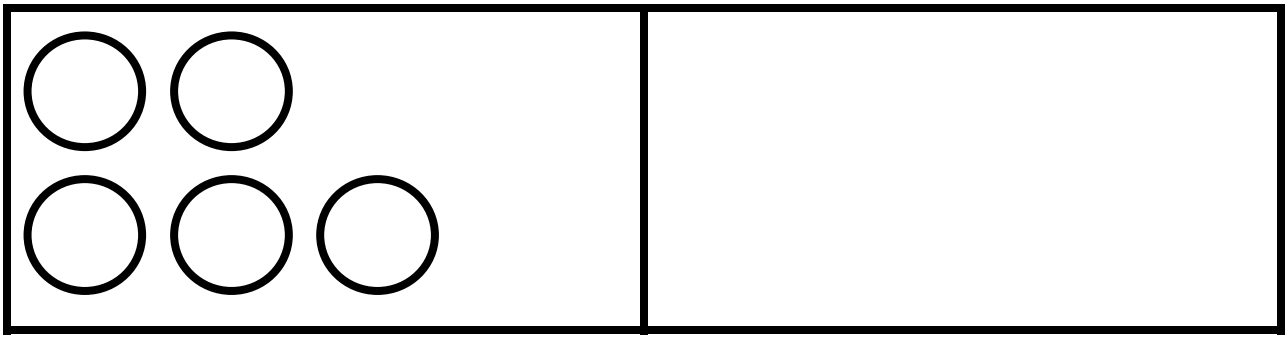

Count the rectangles below. Draw 3 less rectangles in the box.

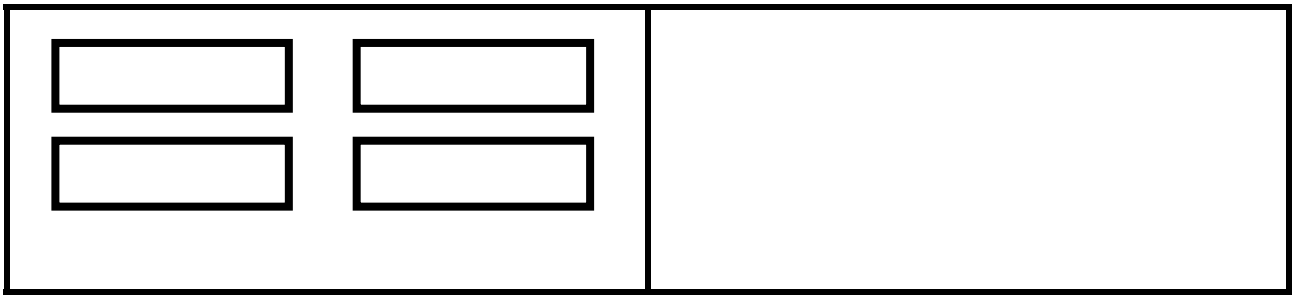

Count the triangles. Draw an equal number triangles in the box.

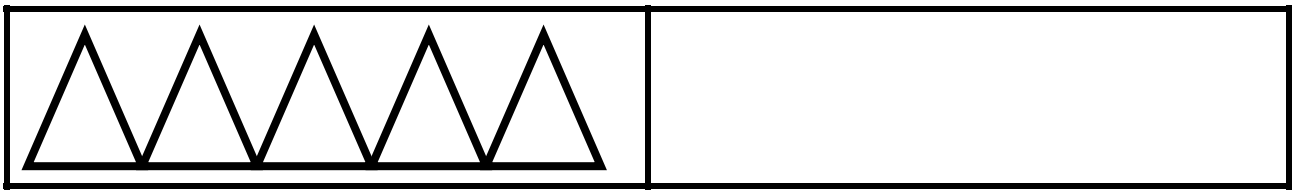

Critical Thinking Exercise:

1. How many shapes in total were drawn for you? _____

2. How many total shapes did you draw? _____

Tons of Free Math Worksheets at: © www.mathworksheetsland.com