1. Which of the following statements is correct?

A. All natural numbers are whole numbers, all whole numbers are integers
B. All whole numbers are integers, all integers are natural numbers
C. All integers are whole numbers, all natural numbers are integers
D. All integers are whole numbers, all integers are natural numbers

Right Answer:: A

2. The value of $+|7|+|5|-|7|-|-3|$, where $|.|$ is absolute value of an integer is _____.

A. 0
B. 1
C. 2
D. 3

Right Answer:: C

3. The value of (- 5) ´ (- 4) ´ (- 3) ´ (- 2) ´ (- 1) ´ 0 + 0 ´ (1) ´ (2) ´ (3) ´ (4) ´ (5) is _____.

A. 120
B. -120
C. 240
D. 0

Right Answer:: D

4. Which pair of numbers does not have a product equal to 36?

A. {- 4, -9}
B. {-3, -12}
C. $\left\{\frac{1}{2},-72\right\}$
D. {1, 36}

Right Answer:: C

5. A rational number $\frac{-2}{3}$

A. Lies to the left side of 0 on the number line
B. Lies to the right side of 0 on the number line
C. It is not possible to represent on the number line
D. Cannot be determined on which side the number lies

Right Answer:: A

6. How many pieces of equal size can be cut from a rope of 30 metres long, each measuring $3\frac{3}{4}$ metres?

A. 8
B. 10

C. 6
D. 12

Right Answer:: A

7. For any two rational numbers x and y which of the following properties are correct?
(1) x < y
(2) x = y
(3) x > y

A. Only 1 and 2 are correct
B. Only 2 and 3 are correct
C. Only 2 is correct
D. All 1, 2 and 3 are correct

Right Answer:: D

8. Which of the following statements is true?

A. 1 and -1 are reciprocal of themselves
B. Zero has no reciprocal
C. The product of two rational numbers is a rational number
D. All of the above

Right Answer:: D

9. The value of x so that $\frac{3}{4}(7x-1)-\left(2x-\frac{1-x}{2}\right)=x+\frac{3}{2}+$ is _____.

A. 2
B. 3
C. 1
D. 0

Right Answer:: C

10. If $\sqrt{1+\frac{x}{144}}=\frac{13}{12}$, then x is equal to _____.

A. 0
B. 12
C. 13
D. 25

Right Answer:: D

11. A person tra velled $\frac{5}{8}$th of the distance by train, $\frac{1}{4}$th by bus and the remaining 15 km by boat. The total distance travelled by him was _____.

A. 90 km
B. 120 km
C. 150 km

D. 180 km

Right Answer:: B

12. If $7x + 3 = 17$, what is the value of $7x - 3$?

A. 14
B. 11
C. 0
D. -3

Right Answer:: B

13.

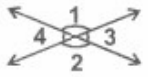

Which of the following is false?

A. $\angle 1 = \angle 2$
B. $\angle 1 + \angle 3 = 180°$
C. $\angle 1 = \angle 4$
D. $\angle 3 = \angle 4$

Right Answer:: C

14.

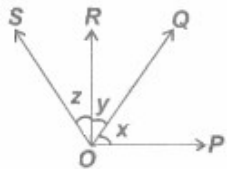

In the given figure ÐPOR = 90° and OQ bisects ÐPOS, then the value of 2y + z is _____.

A. 60°
B. 45°
C. 90°
D. 30°

Right Answer:: C

Which of the following statements is true?

p : A ray OP is denoted by $\overrightarrow{OP}$

15. q : A line AB is denoted by $\overrightarrow{AB}$

A. Both p and q are true
B. p is true and q is false
C. p is false and q is true
D. Both p and q are false

Right Answer:: B

16. The angle between two hands of a clock at 4 : 30 pm is _____

A. 45°

B. 90°
C. 180°
D. 60°

Right Answer:: A

17.

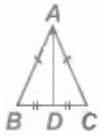

In the given ΔABC if AB = AC and BD = DC, then ÐADC = _____

A. 60°
B. 120°
C. 90°
D. 45°

Right Answer:: C

18. In ΔABC, AB = AC and AD is perpendicular bisector of BC. The property by which ΔADB is not congruent to ΔADC is _____.

A. SAS property
B. SSS property
C. RHS property
D. AAA property

Right Answer:: D

19. If the two legs of a right angled triangle are equal and the square of the hypotenuse is 100 cm^2, then the length of each leg is _____

A. 10 cm
B. $5\sqrt{2}$ cm
C. $10\sqrt{2}$ cm
D. $13\sqrt{2}$ cm

Right Answer:: B

20. Which of the following statement(s) is/are true?

A. In an isosceles triangle, the angles opposite to equal sides are equal.
B. The bisector of the vertical angle of an isosceles triangle bisects the base at right angles.
C. If the hypotenuse and an acute angle of one right angled triangle is equal to the hypotenuse and the corresponding acute angle of another triangle, then the triangles are congruent.
D. All of the above.

Right Answer:: D

21. P can do a piece of work in 9 days. Q is 50% more efficient than P. The number of days it takes Q to do the same piece of work is _____.

A. $13\frac{1}{2}$
B. $4\frac{1}{2}$
C. 6
D. 3

Right Answer:: C

22. A man buys a radio for Rs. 600 and sells it at a gain of 25%. He sold the radio for _____.

A. Rs.700
B. Rs.750
C. Rs.900
D. Rs.1000

Right Answer:: B

23. A business man sells shirts at a profit of $12\frac{1}{2}$% and invests the proceeds to buy pants which he sells at a profit of 20%. If he makes a net profit of Rs. 700, the cost of the shirts is _____.

A. Rs.2300
B. Rs.2500
C. Rs.2000
D. Rs.2400

Right Answer:: C

24. The CP of 25 articles is equal to the SP of 20 articles. Then gain % is _____.

A. 25%
B. 20%
C. 30%
D. 50%

Right Answer:: A

25. An object is dropped from a small plane flying at a height of 1000 cm above the ground. As the object falls, d, its distance above the ground after t seconds is given by the formula below $d = -16t^2 + 1000$. How far above the ground is the object, when it has fallen for 4 seconds?

A. 984 cm
B. 936 cm
C. 872 cm
D. 744 cm

Right Answer:: D

26. Simplify $(a^3 - 2a^2 + 4a - 5) - (- a^3 - 8a + 2a^2 + 5)$

A. $2a^3 + 7a^2 + 6a -10$

B. $2a^3 + 7a^3 + 12a - 10$
C. $2a^3 - 4a^2 + 12a - 10$
D. $2a^3 - 4a^2 + 6a - 10$

Right Answer:: C

27. On simplification the product of given expression $\left(x - \frac{1}{x}\right)\left(x + \frac{1}{x}\right)\left(x^2 + \frac{1}{x^2}\right)$ is _____.

A. $x^3 - \frac{1}{x^3}$
B. $x^3 + \frac{1}{x^3}$
C. $x^4 - \frac{1}{x^4}$
D. $x^4 + \frac{1}{x^4}$

Right Answer:: C

28. By how much is $a^4 + 4a^2b^2 + b^4$ more than $a^4 - 8a^2b^2 + b^4$?

A. $12\ a^2\ b^2$
B. $-\ 12a^2\ b^2$
C. $2a^4 + 2b^4$
D. $10\ a^2b^2$

Right Answer:: A

29. The value of $a^b - b^a$, if $a = 3$, $b = 7$ is _____.

A. 1825
B. 1840
C. 1844
D. 1850

Right Answer:: C

30. $\left[\left\{\left(-\frac{1}{2}\right)^2\right\}^{-2}\right]^{-1} = ?$

A. $\frac{1}{16}$
B. 16
C. $\frac{-1}{16}$
D. -16

Right Answer:: A

31. By what number should we multiply 4^{-3} so that the product may be equal to 64?

A. 4^5
B. 2^{12}
C. 2^6
D. 2^8

Right Answer:: B

32. Express 0.0084 in scientific notation.

A. 84×10^{-4}
B. 8.4×10^{-3}
C. 0.84×10^{-2}
D. 8.4×10^{-5}

Right Answer:: B

33.

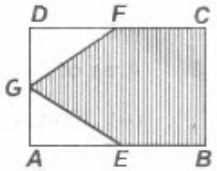

Calculate the area of the shaded region of the following figure. ABCD is a rectangle having length 30 cm, breadth 20 cm. E, F and G are midpoints of AB, CD and AD respectively.

A. 400 cm^2
B. 450 cm^2
C. 375 cm^2
D. 325 cm^2

Right Answer:: B

34. The length of a minute hand of a wall clock is 8.4 cm. Find the area swept by it in half an hour.

A. 100 cm^2
B. 110.88 cm^2
C. 120 cm^2
D. 130 cm^2

Right Answer:: B

35. The area of two circles are in the ratio 25 : 36. Then the ratio of their circumference is _____

A. 6:5
B. 3:4
C. 4:3
D. 5:6

Right Answer:: D

36. A horse is tied to one corner of a rectangular field, 60 m by 40 m, by a rope 14 m long. On how much area can the horse graze?

A. 150 m^2

B. 154 m^2
C. 160 m^2
D. 165 m^2

Right Answer:: B

37. There are two teams A and B in a football match. A coin is tossed to decide which team starts the game. The probability that team A will start the game is _____

A. 0
B. $\frac{1}{2}$
C. 1
D. $\frac{1}{4}$

Right Answer:: B

38.

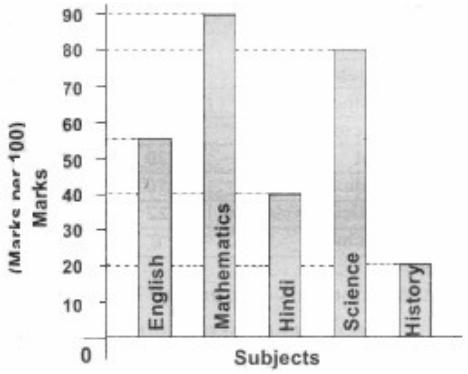

Read the following graph and answer the question given below:

What is the percentage obtained by the student?

A. 80%
B. 63%
C. 57%
D. 90%

Right Answer:: C

39. Mean of first six prime numbers is _____.

A. 4.83
B. 6.83
C. 5.83
D. 7.83

Right Answer:: B

40. After rotating by 60° about a centre, a figure looks exactly the same as at its original position. At what other angle will this happen for the figure?

A. 120°
B. 100°

C. 150°
D. 90°

Right Answer:: A

41.

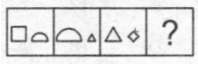

Find the appropriate figure from the answer figures so that question figures form a series.

A. 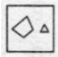

B. 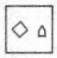

C. 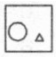

D. 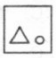

Right Answer:: B

42. If A is B's brother, B is C's sister and C is D's father then D is A's

A. Brother
B. Sister
C. Nephew
D. Data inadequate

Right Answer:: C

43. A die has A, B, C, D written in a clockwise order on the adjacent faces and E & F at the top and bottom respectively. When C is at the top, what will be at the bottom?

A. B
B. A
C. C
D. F

Right Answer:: B

44. Two hours later would be as long until midnight. What time is it now?

A. 18:30
B. 20:00
C. 21:00
D. 22:00

Right Answer:: D

45.

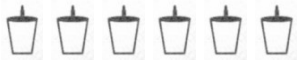

Ram and his mom are baking cupcakes. The recipe calls for one egg for every dozen cupcakes. Ram finds five eggs in his refrigerator and makes a chart to see how many cupcakes he can make.

Eggs	1	2	3	4	5

Cupcakes	12	24	36	48	-

What is the missing value in the chart?

A. 17
B. 49
C. 60
D. 72

Right Answer:: C

46. Ela can run 100 metres in 20 seconds. If she competes in the 400 metres race, about how many seconds will it take her to run the race?

A. 5 secs
B. 4 secs
C. 80 secs
D. 20 secs

Right Answer:: C

47.

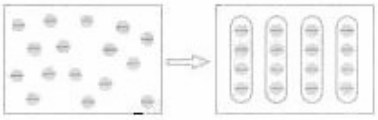

Choose the expression represented by the model.

A. 16 ÷ (- 4)
B. 16 ÷ 4
C. -16 ÷ 4
D. None of these

Right Answer:: B

48. What kind of answer results when a rational number is multiplied by zero?

A. The answer is zero
B. The answer is the original number
C. The answer depends on the original number
D. The answer is the opposite sign of the original number

Right Answer:: A

49. Which model best represents the expression $\frac{1}{2} \times \frac{2}{3}$?

A. 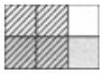

B. 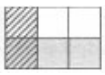

C. 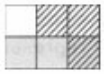

D. 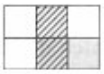

Right Answer:: A

50.

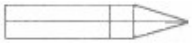

How many rectangles are there in the given figure ?

A. 6
B. 7
C. 8
D. 9

Right Answer:: D